Complete the worksheet.

Remember! Look closely at the size of the parts.

Comparing Fractions

1

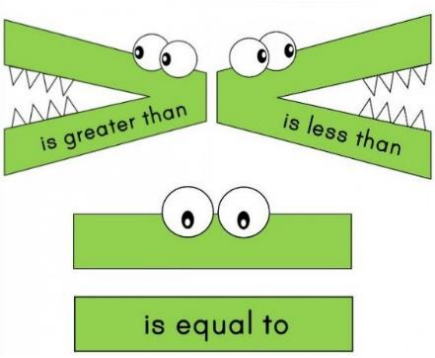

Compare the fractions and fill in the blanks.
Shade the bars to help you.

(a) $\frac{1}{3}$

$\frac{1}{5}$

☐ is greater than ☐.

(b) $\frac{1}{6}$

$\frac{1}{5}$

☐ is greater than ☐.

(c) $\frac{1}{11}$

$\frac{1}{3}$

☐ is smaller than ☐.

2 Compare the fractions and fill in the blanks with fractions, > or <. Shade the bars to help you.

(a) $\frac{1}{2}$

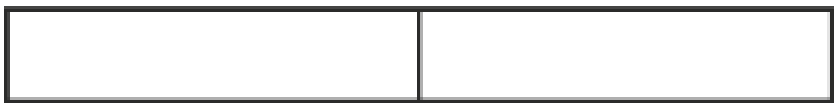

$\frac{1}{10}$

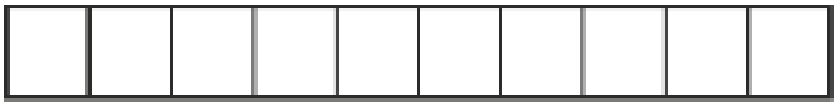

[ ] is greater than [ ].

[$\frac{1}{2}$] [ ] [$\frac{1}{10}$]

(b) $\frac{1}{4}$

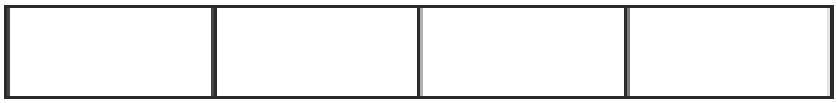

$\frac{1}{6}$

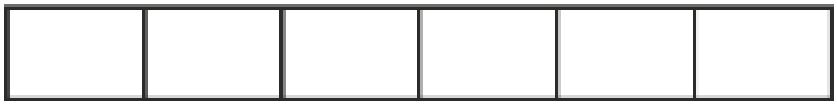

[ ] is smaller than [ ].

[$\frac{1}{6}$] [ ] [$\frac{1}{4}$]