Guided Practice

1 Find the missing numerators.

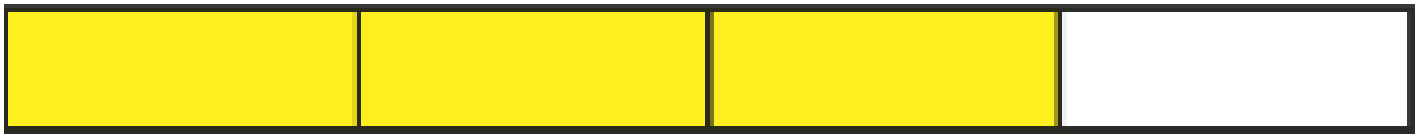

$\frac{3}{4}$

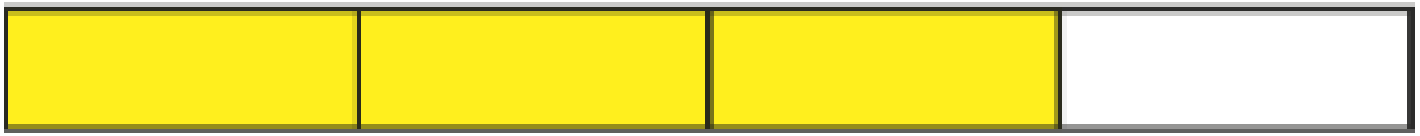

$\frac{3}{4} = \frac{\square}{12}$

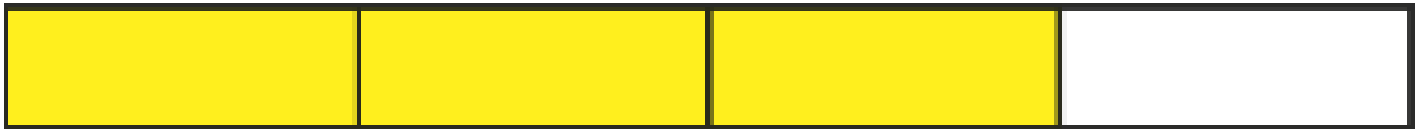

$\frac{3}{4} = \frac{\square}{8}$