Worksheet:

Use the space next to each question to write out the parts like we did with the practice questions.

(a)

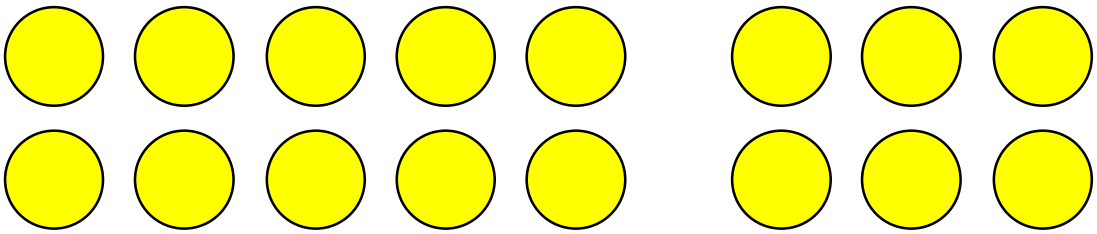

16 – 7 = ☐

(b)

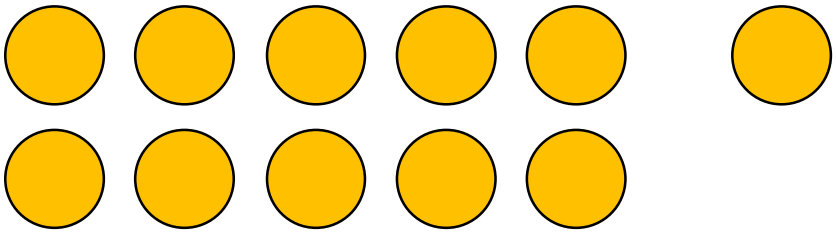

11 – 4 = ☐

Use the space next to each question to write out the parts like we did with the practice questions.

(c)

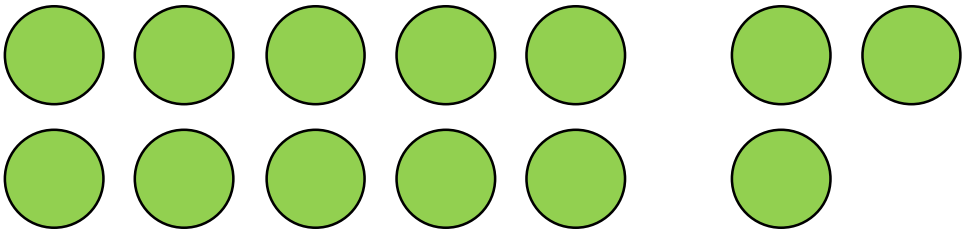

13 – 6 = ☐

For the last question, you'll need to **draw the counters yourself** and follow the same steps as before.

(d)

14 – 8 = ☐