Analogue Time – Half Past **Answers**

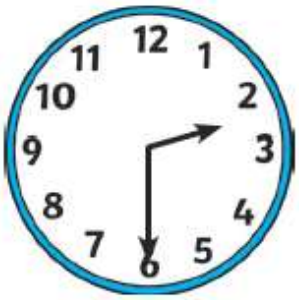
half past 2

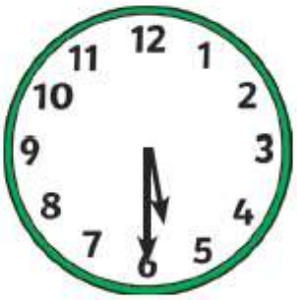
half past 5

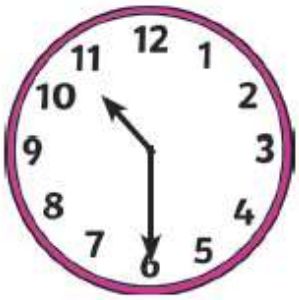
half past 10

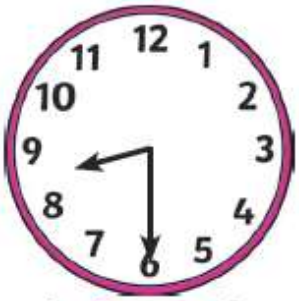
half past 8

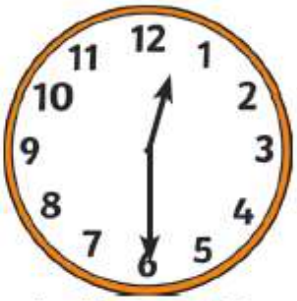
half past 12

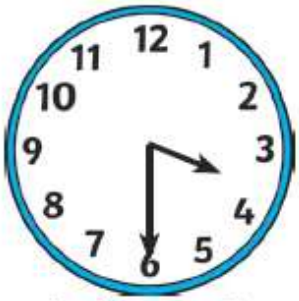
half past 3

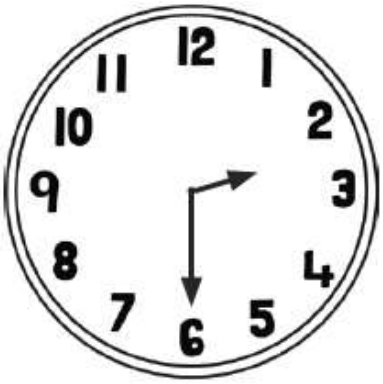

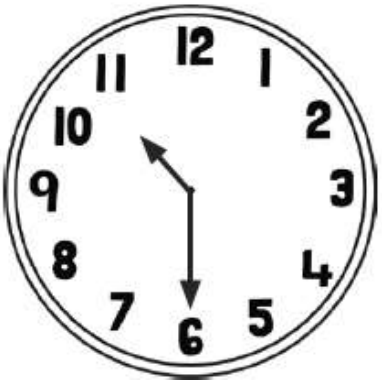

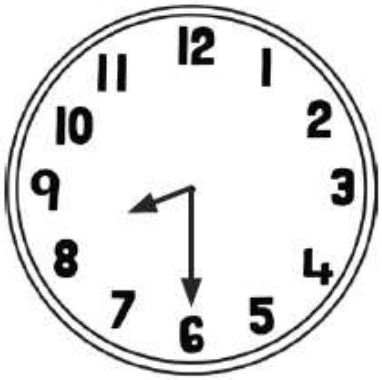

Write the time shown on each clock.

Half past	**Half past**	**Half past**
2	**10**	**8**