2 Write the amount of money shown.

Example 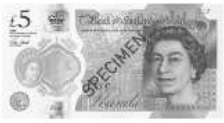	5 pounds
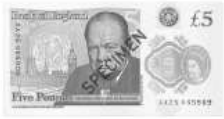	5 pounds
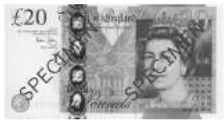	20 pounds
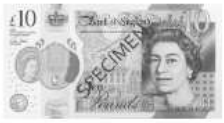	10 pounds
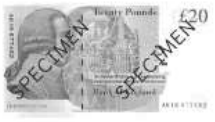	20 pounds
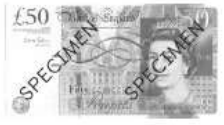	50 pounds

NSPM-UK 1B_C17.indd 123 16/12/14 11:14 AM

3

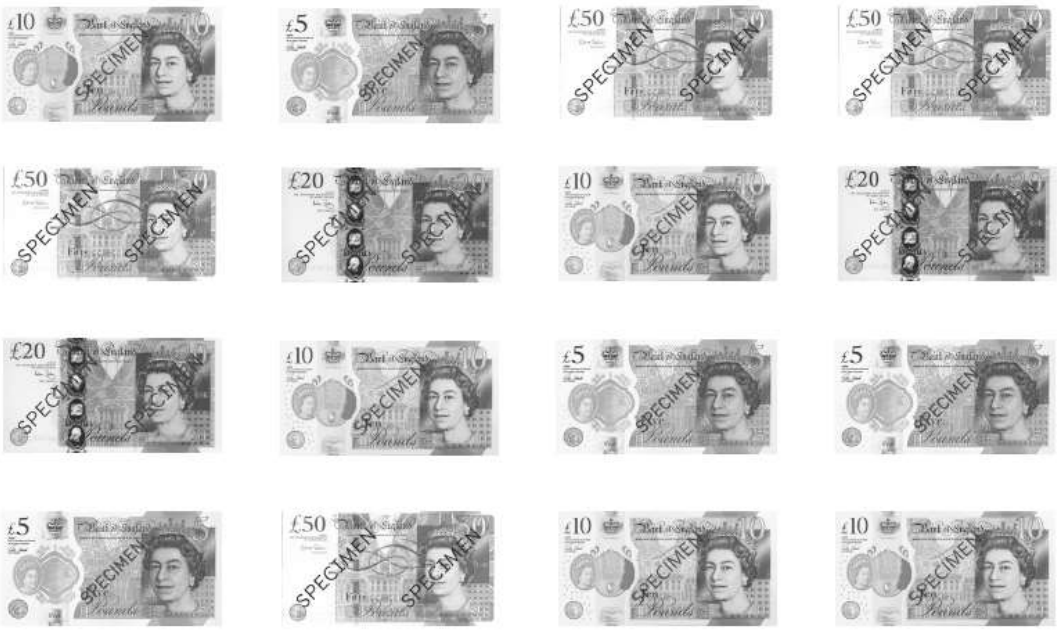

Count.
Complete the table.

picture	amount	number of notes
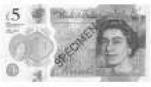	5 pounds	4
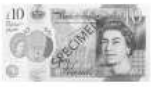	10 pounds	5
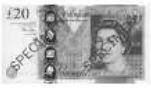	20 pounds	3
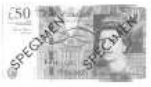	50 pounds	4

NSPM-UK 1B_C17.indd 124 16/12/14 11:14 AM