2 Write the amount of money shown.

Example 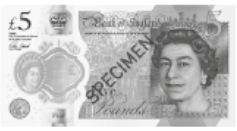	5 pounds
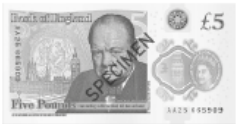	
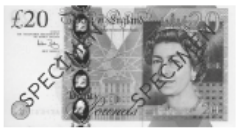	
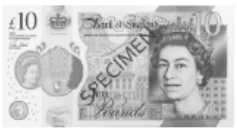	
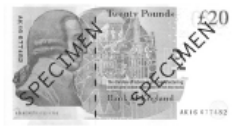	
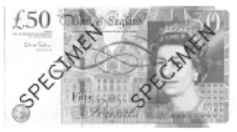	

NSPM-UK 1B_C17.indd 123 16/12/14 11:14 AM

Copyright © 2014 Maths — No Problem! and produced in collaboration with Shing Lee Publishers Pte Ltd.

3

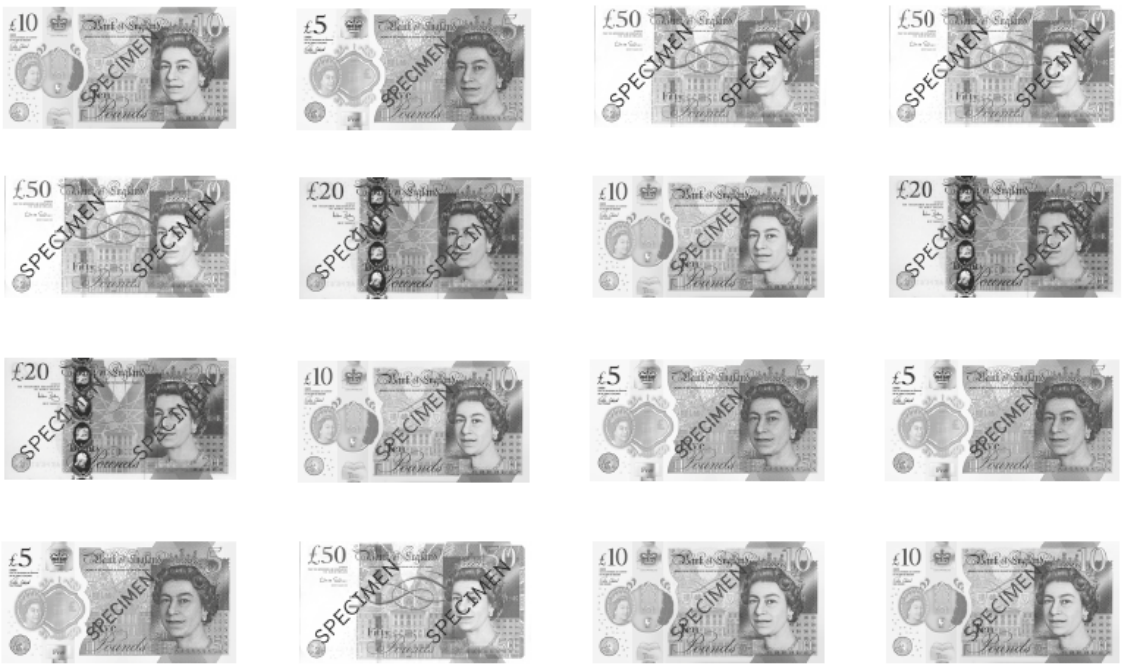

Count.
Complete the table.

picture	amount	number of notes
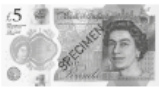	5 pounds	4
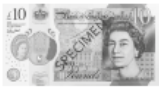		
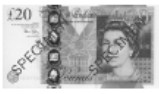		
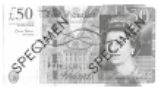		

NSPM-UK 1B_C17.indd 124 16/12/14 11:14 AM

Copyright © 2014 Maths — No Problem! and produced in collaboration with Shing Lee Publishers Pte Ltd.