World Time Zones

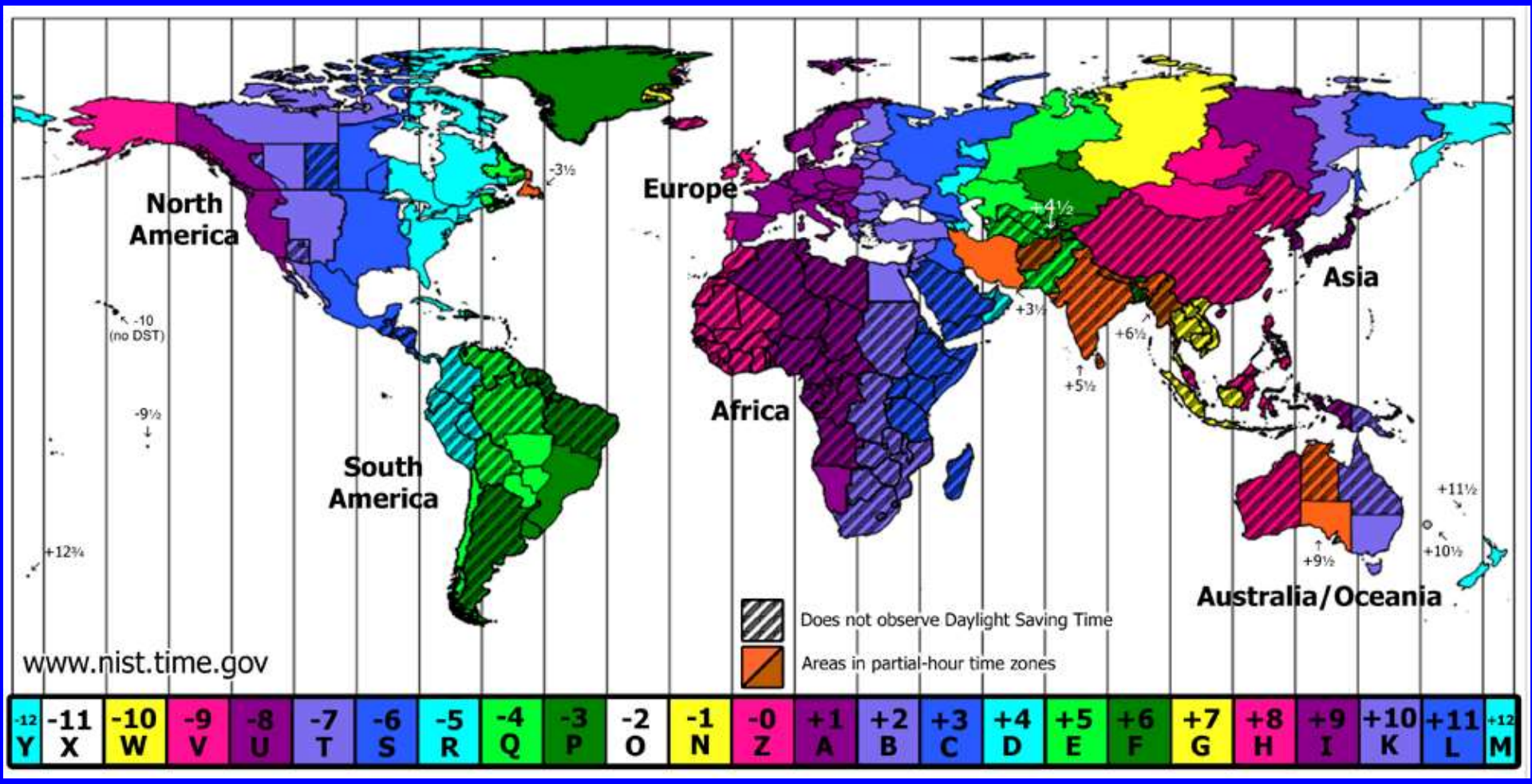

What's the Time in...?

I can explain the position and significance of time zones.

	London 06:00	Rio de Janeiro _____	
	London 10:00	New York _____	
	London 07:00	Washington _____	
	London 21:00	Edinburgh _____	
	London 14:00	Milan _____	
	London _____	Helsinki 14:00	
	London _____	Sydney 18:00	