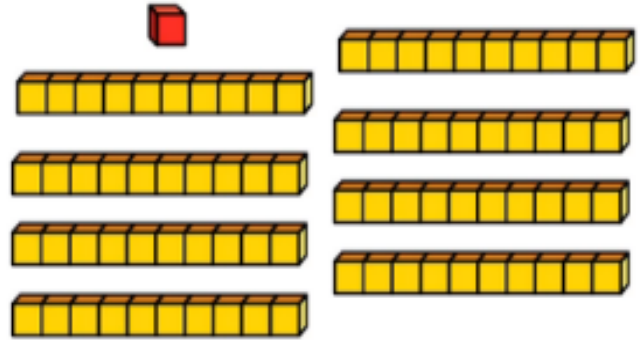


1

$$81 \div 3 =$$

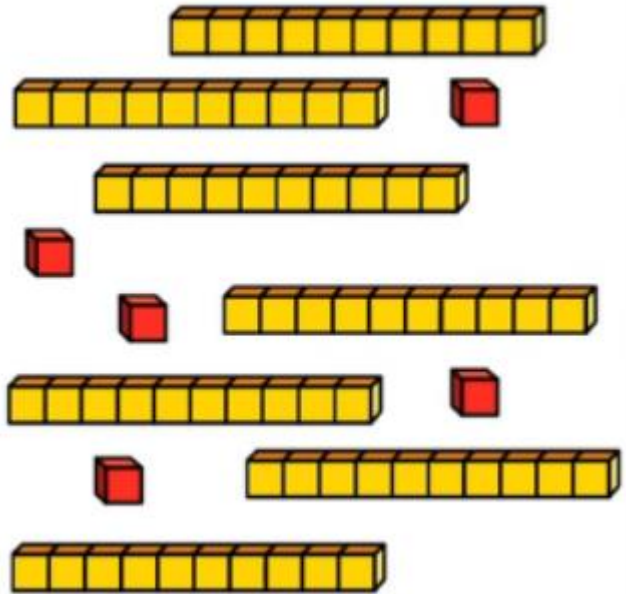
Tens	Ones



2

$$75 \div 3 =$$

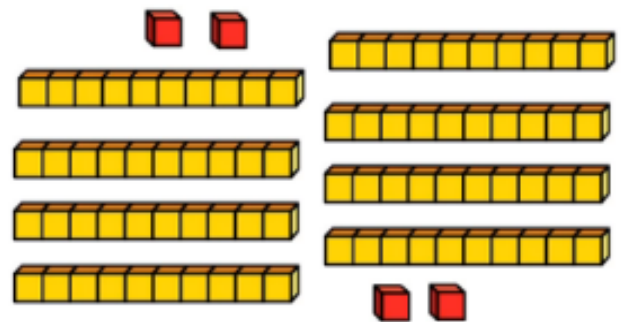
Tens	Ones



3

$$84 \div 4 =$$


Tens	Ones



4

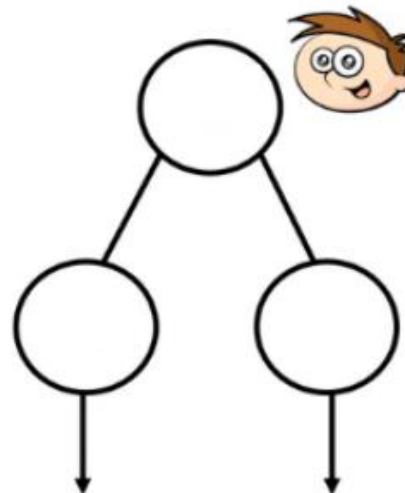
Whitney

$$63 \div 3 =$$



Teddy

$$52 \div 4 =$$



5



a) If this money is shared equally between Josh, Andreea and Keelan, how much do they get each?



b) If this money is shared equally between Josh, Andreea, Kenzie and Keelan, how much do they get each?