Complete the worksheets.

Finding Right Angles

1 Each figure below is made up of two lines.
Circle the figures that make at least one right angle.

(a)

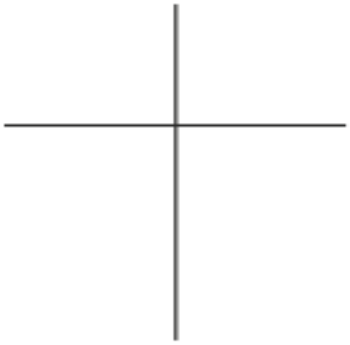

(b)

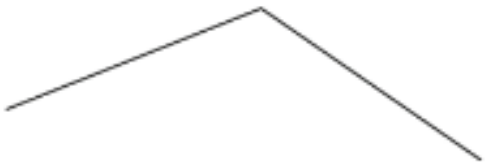

(c)

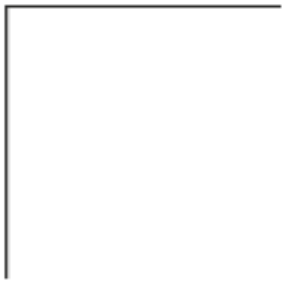

(d)

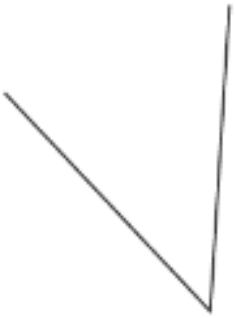

(e)

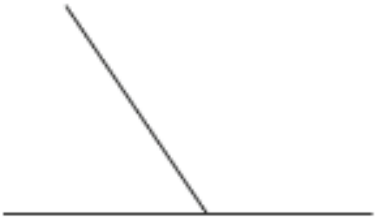

(f)

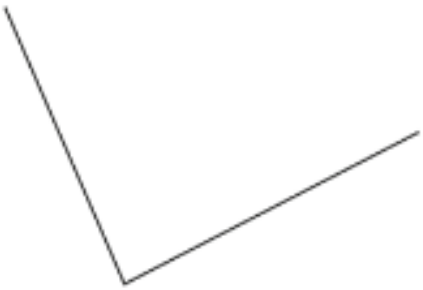

2 Mark all the right angles in the shapes below and then write down how many you found.

(a)

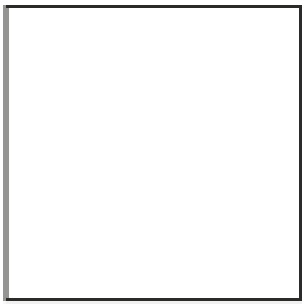

(b)

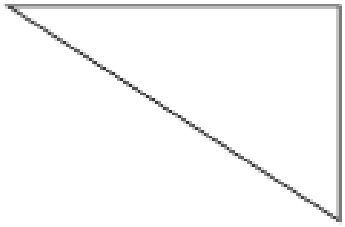

(c)

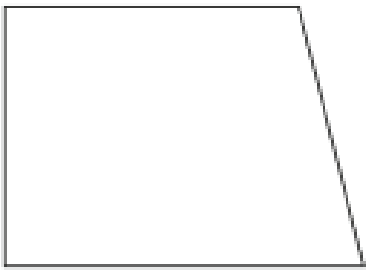

(d)

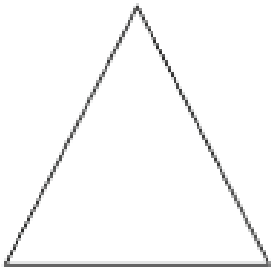

(e)

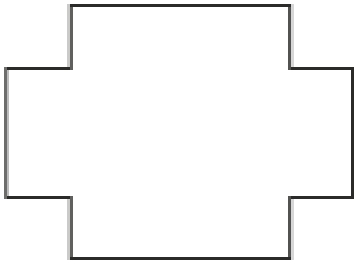

(f)

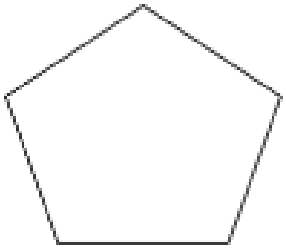

3 State whether or not there are any right angles in the following objects.

Object	Are there any right angles? (Yes / No)
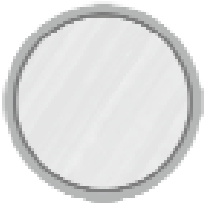	
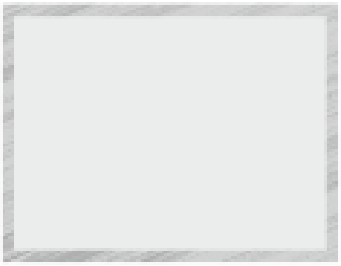	
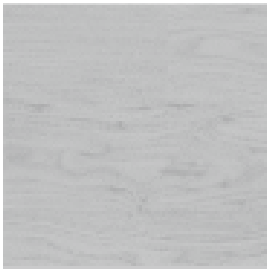	
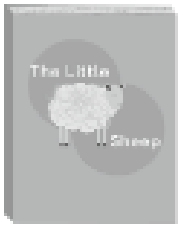	