3 Name the acute angles, the obtuse angles and the right angles.

(a)

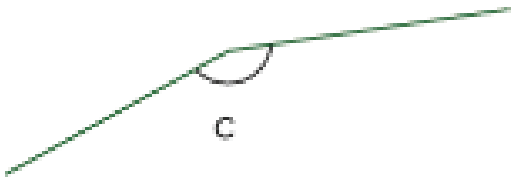

angle

(b)

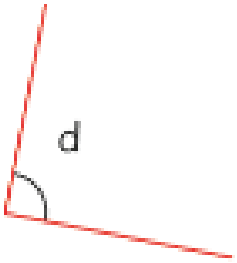

angle

(c)

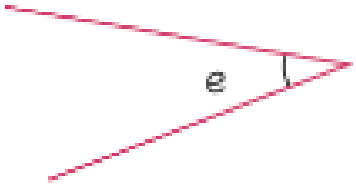

angle

(d)

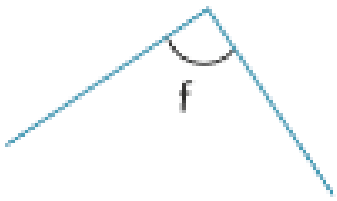

angle

(e)

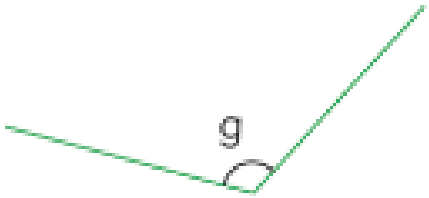

angle

(f)

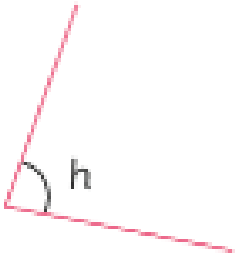

angle