



Comparing Height and Length

1 Circle the correct answer.

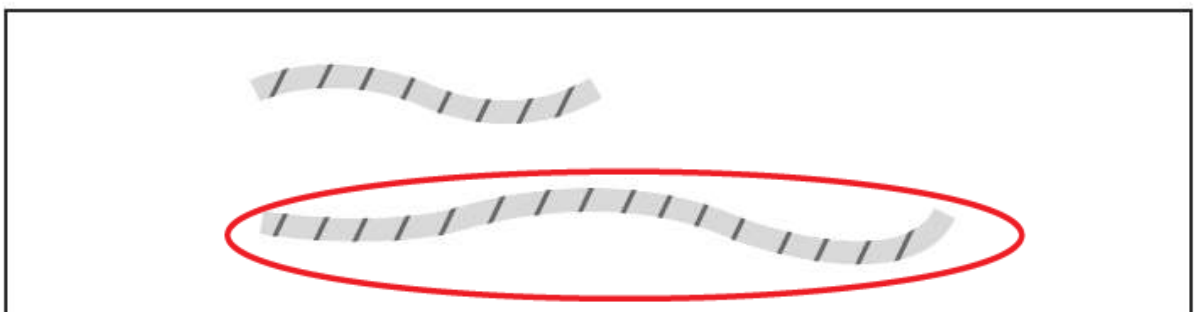
(a) Who is taller?



(b) Which is shorter?




(c) Which is longer?



2 Compare using taller, longer or shorter.


(a)



The house is **shorter** than the building.

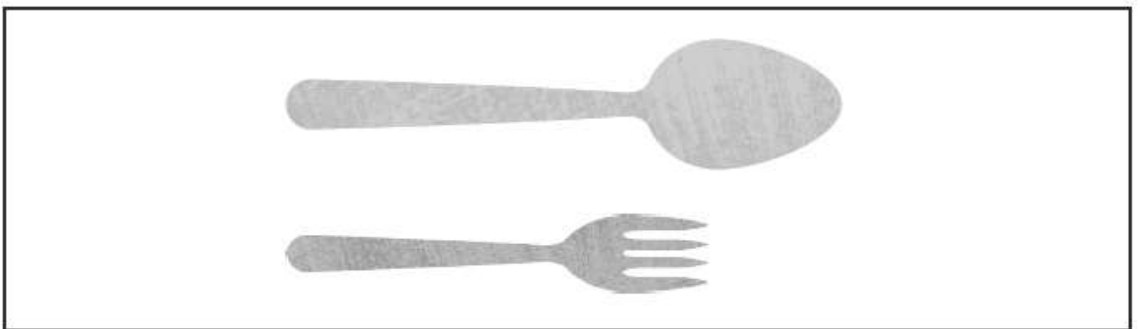
The building is **taller** than the house.

(b)



The pen is **longer** than the pencil.


(c)




The spoon is **longer** than the fork.

3 Draw

(a) a shorter fish,



(b) a taller animal,



(c) another key that is as long as the key below.

