



# Comparing Height and Length

1 Circle the correct answer.

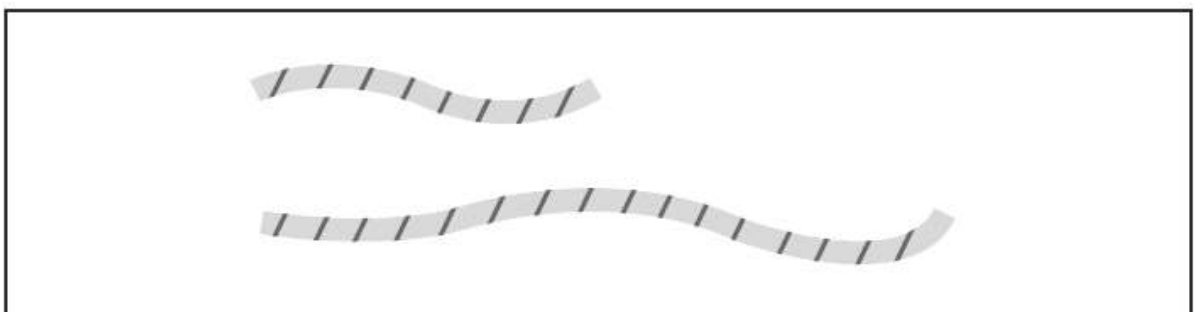
(a) Who is taller?



(b) Which is shorter?




(c) Which is longer?



2 Compare using taller, longer or shorter.


(a)



The house is  than the building.

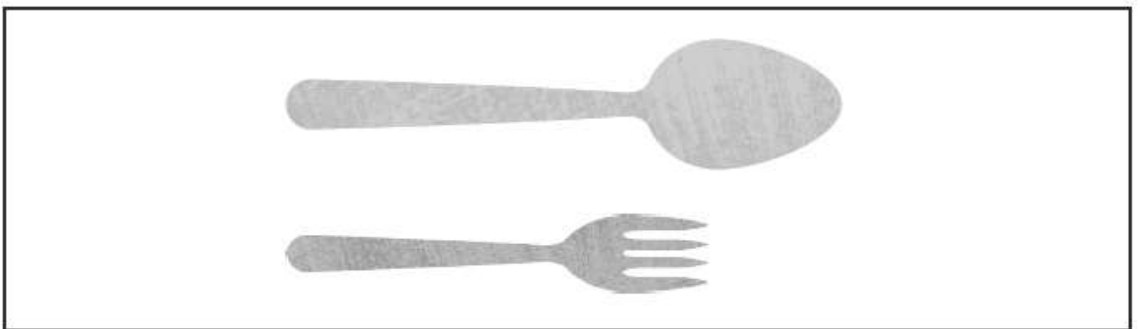
The building is  than the house.

(b)



The pen is  than the pencil.


(c)




The spoon is  than the fork.

3 Draw

(a) a shorter fish,



(b) a taller animal,



(c) another key that is as long as the key below.

