Cross off each item as you share out the objects.

If you cannot print this sheet, draw yourself circles instead.

E.g. for the first question, draw 12 circles and 2 plates.

a)

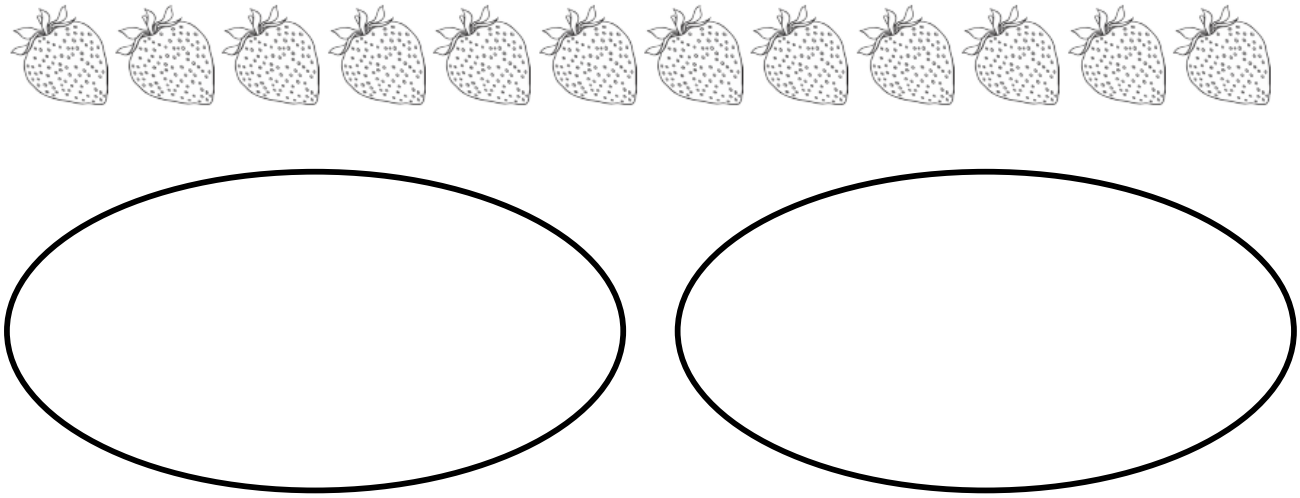

12 ÷ 2 =

b)

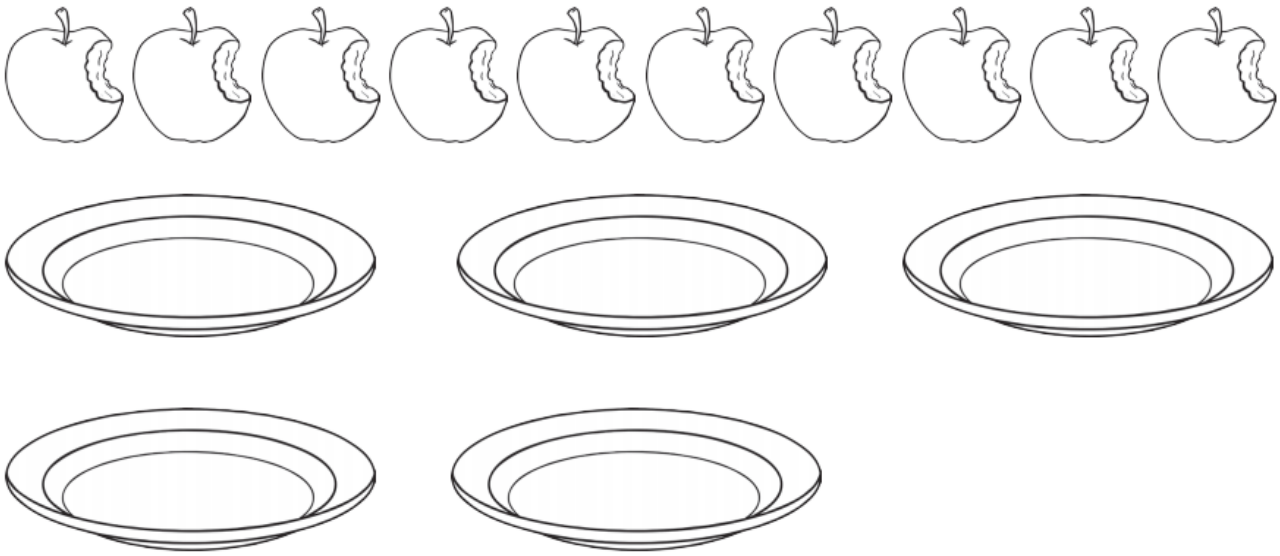

10 ÷ 5 =

c)

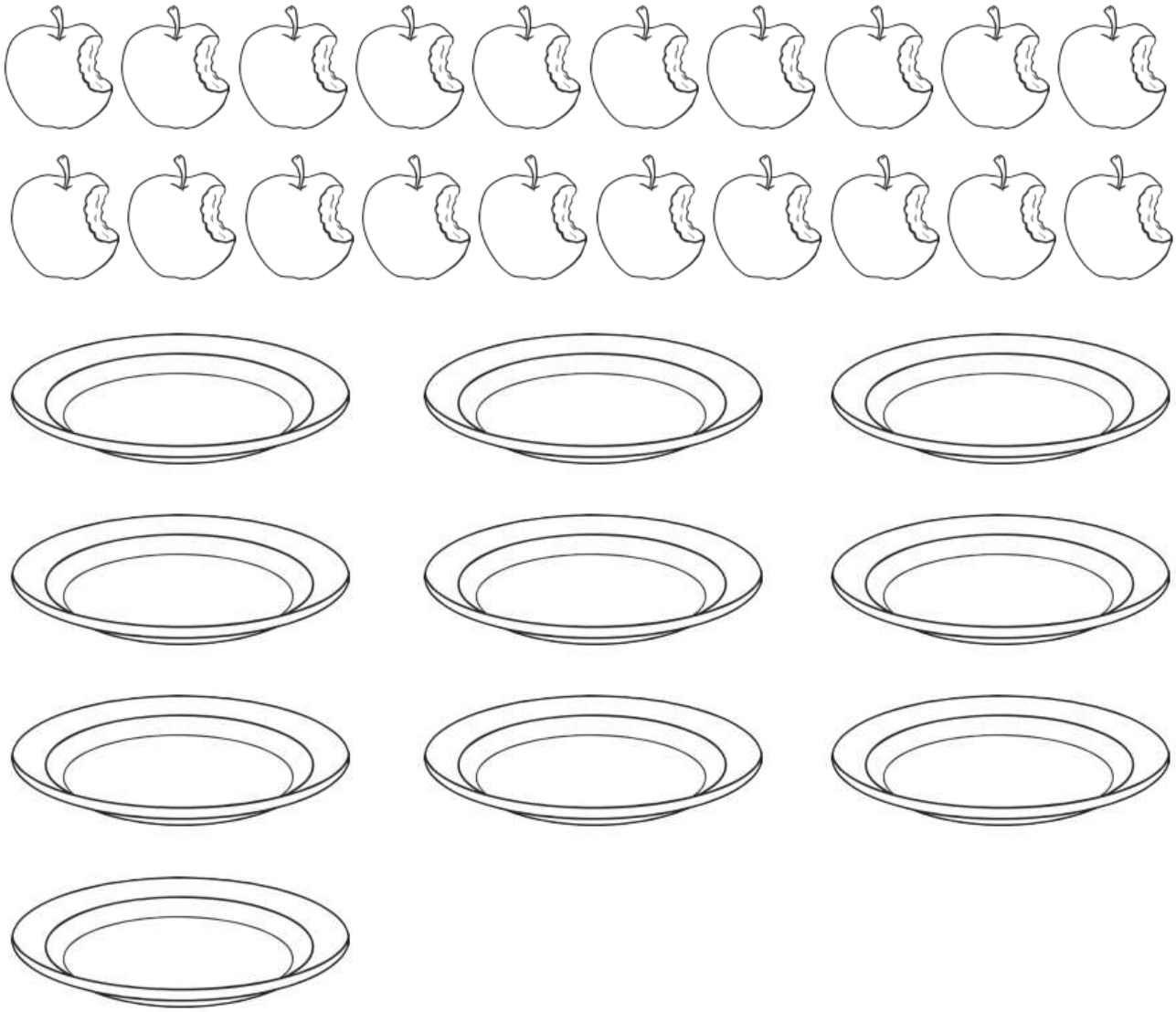

20 ÷ 10 =

d)

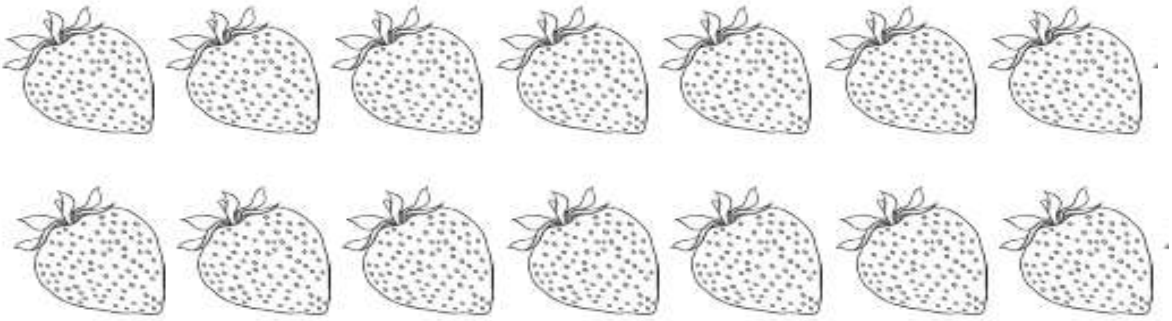

14 ÷ 2 =