Worksheet 2

Identifying Parallel Lines

1 Circle the pairs of lines that are parallel.

(a)

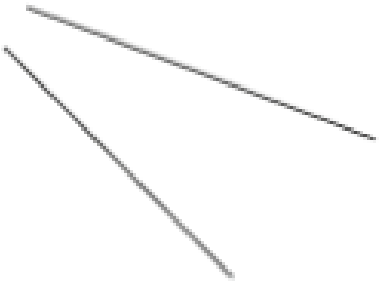

(b)

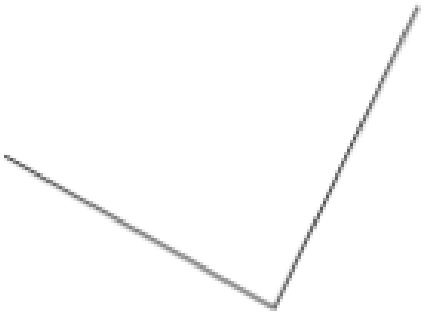

(c)

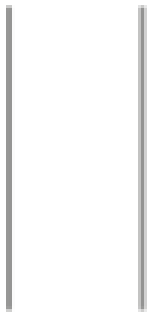

(d)

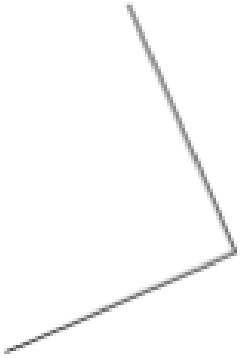

(e)

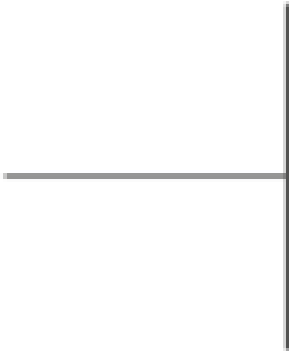

(f)

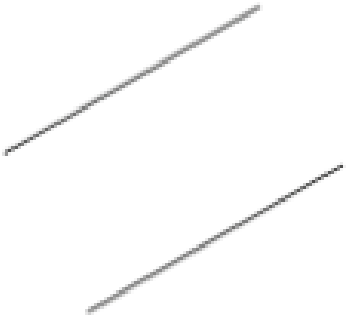

2 Name the pairs of lines that are parallel.

(a)

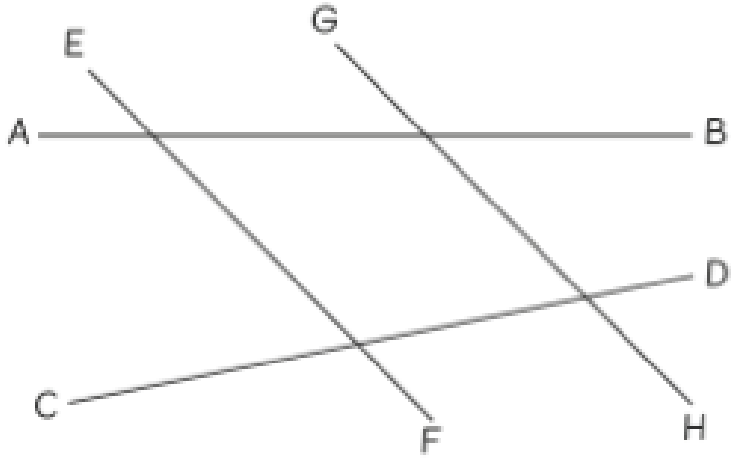

[ ] is parallel to [ ].

(b)

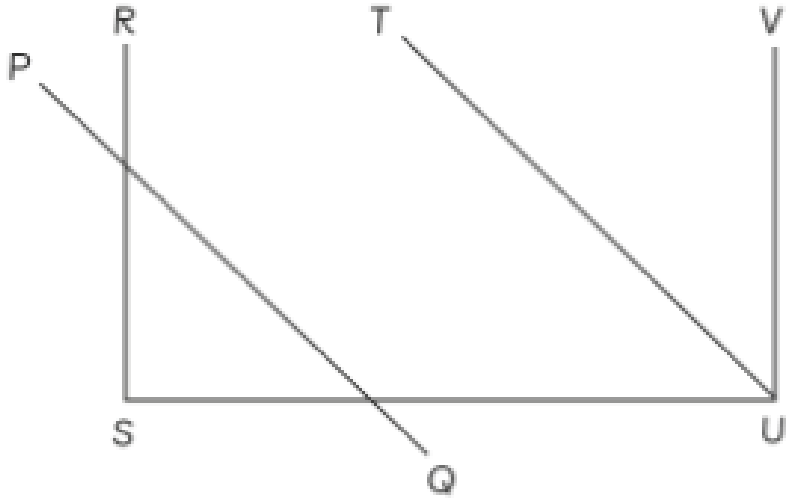

[ ] is parallel to [ ].

[ ] is parallel to [ ].

3 Name the sides that are parallel in each shape.

(a)

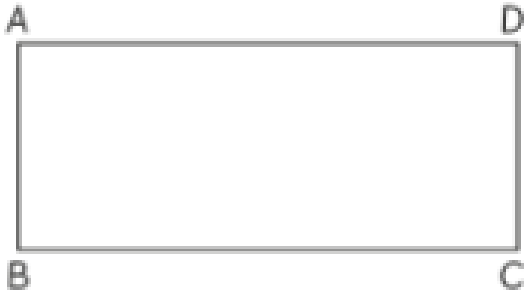

[ ] is parallel to [ ].

[ ] is parallel to [ ].

(b)

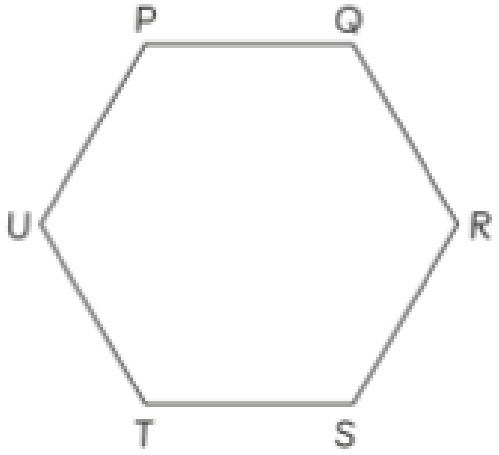

[ ] is parallel to [ ].

[ ] is parallel to [ ].

[ ] is parallel to [ ].

4 Look at the letters below.

EXAMINATION

(a) Complete the table.

description	letters
No parallel lines	
1 pair of parallel lines	
More than 1 pair of parallel lines	

(b) Provide another letter not shown above that has parallel lines.