Name: _____ Class: _____ Date: _____

Worksheet 13

Measuring Time in Hours

Elliott, Emma, Amira and Hannah completed their homework at the same time: at 2:48 p.m. What time did each of them start doing it? Fill in the blanks with the correct time.

name	start time	time spent	end time
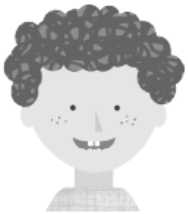 Elliott		I spent 3 hours doing my homework.	2:48 p.m.
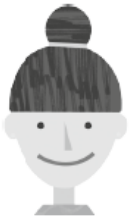 Emma		I did my my homework for 4 hours.	
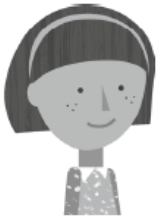 Amira		I only spent 1 hour on my homework.	
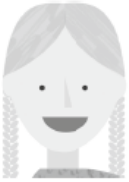 Hannah		I worked for 2 hours and 30 minutes.	

Copyright © 2014 Maths — No Problem! and produced in collaboration with Shing Lee Publishers Pte Ltd.