Name: _____ Class: _____ Date: _____

Worksheet 16

Measuring Time in Minutes

Find the start time for each person's activity below and write it in the table.

name	activity	start time	end time
Sam	Sam took 20 minutes to write an email.		
Lulu	Lulu took 15 minutes to make a sandwich.		
Ravi	Ravi spent 50 minutes drawing a picture.		
Holly	Holly finished reading a book in 45 minutes.		
Emma	Emma talked over the phone for 23 minutes.		04:44
Ruby	Ruby jogged for 36 minutes.		07:02

Copyright © 2014 Maths — No Problem! and produced in collaboration with Shing Lee Publishers Pte Ltd.