Measuring Time in Hours

Sam, Holly and Emma work on their projects in the morning and finish in the afternoon. Find out how long each of them takes to complete the project. Fill in the blanks.

(a) Sam

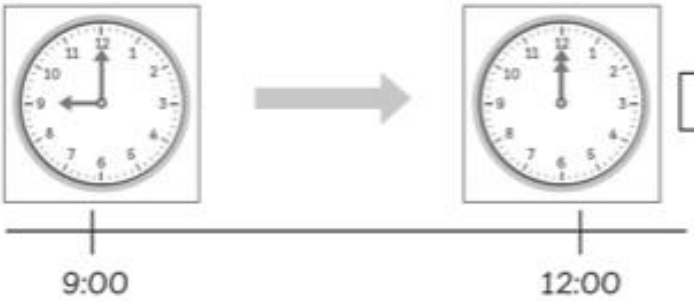

3 hours

(b) Holly

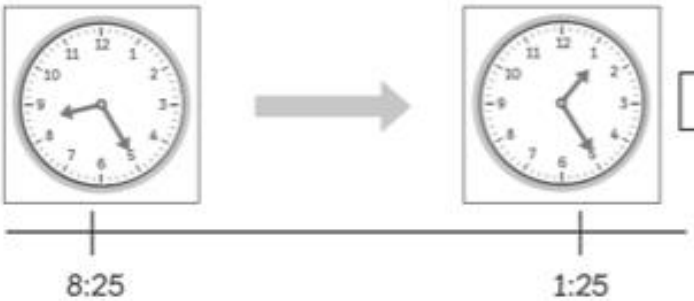

5 hours

(c) Emma

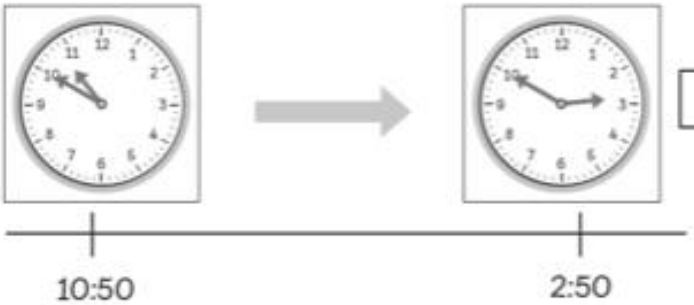

4 hours

Measuring Time in Hours

Complete the table by writing the correct time.

clock	2 hours later	6 hours later
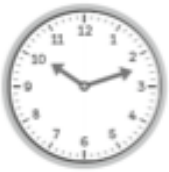	12:12	4:12
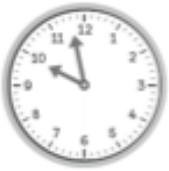	11:58	3:58
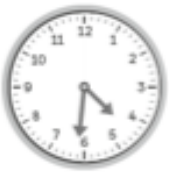	6:31	10:31
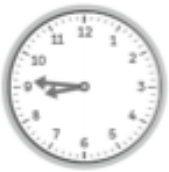	10:46	2:46
01:23	3:23	7:23
11:07	1:07	5:07

Measuring Time in Hours

Elliott, Emma, Amira and Hannah completed their homework at the same time: at 2:48 p.m. What time did each of them start doing it? Fill in the blanks with the correct time.

name	start time	time spent	end time
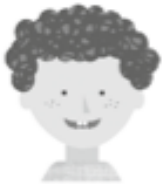 Elliott	11:48 a.m	I spent 3 hours doing my homework.	2:48 p.m.
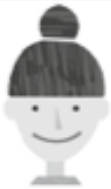 Emma	10:48 a.m	I did my my homework for 4 hours.	
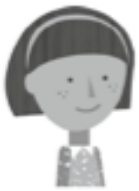 Amira	1:48 p.m	I only spent 1 hour on my homework.	
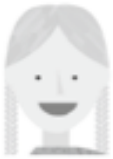 Hannah	12:18 p.m	I worked for 2 hours and 30 minutes.	