Name: _____ Class: _____ Date: _____

Worksheet 3

Making Turns

Describe using **whole, half, quarter** *and* **three-quarter.**

1 (a)

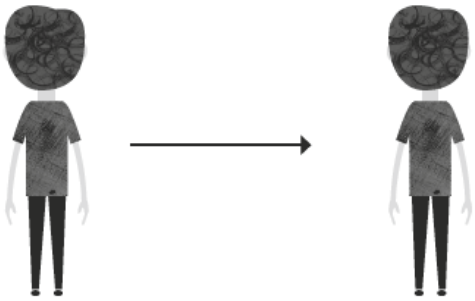

_____ turn

(b)

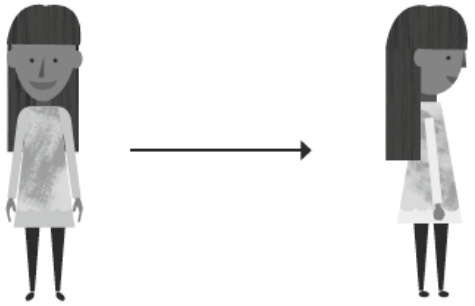

_____ turn

(c)

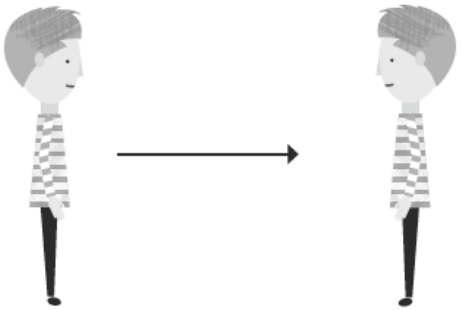

_____ turn

(d)

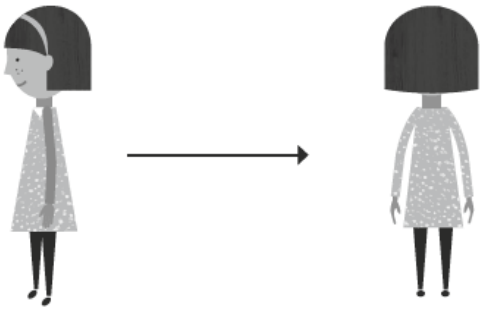

_____ turn

Copyright © 2014 Maths — No Problem! and produced in collaboration with Shing Lee Publishers Pte Ltd.

2 (a)

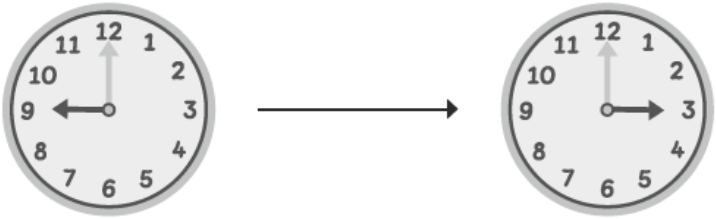

turn

(b)

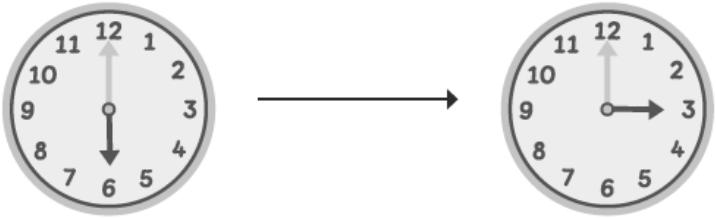

turn

(c)

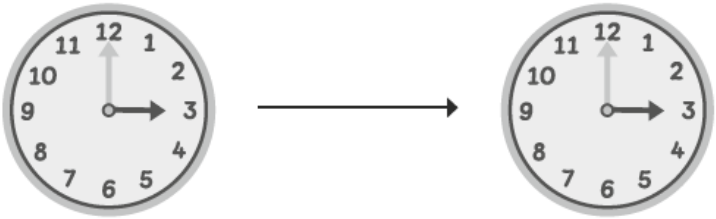

turn

(d)

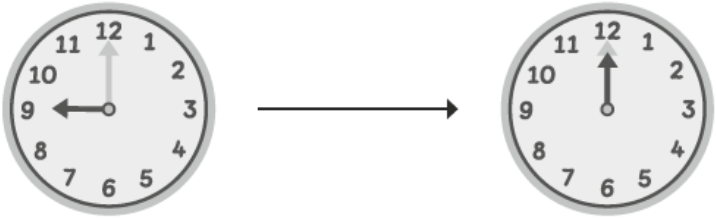

turn

Copyright © 2014 Maths — No Problem! and produced in collaboration with Shing Lee Publishers Pte Ltd.