Mathematics

Describing and completing number patterns

Mrs Bramble and Miss Sidhu

Independent Task

16, 17, 18, ___, 20, 21, ___

Complete the pattern by finding out if it increases or decreases and by how many each time.

Independent Task

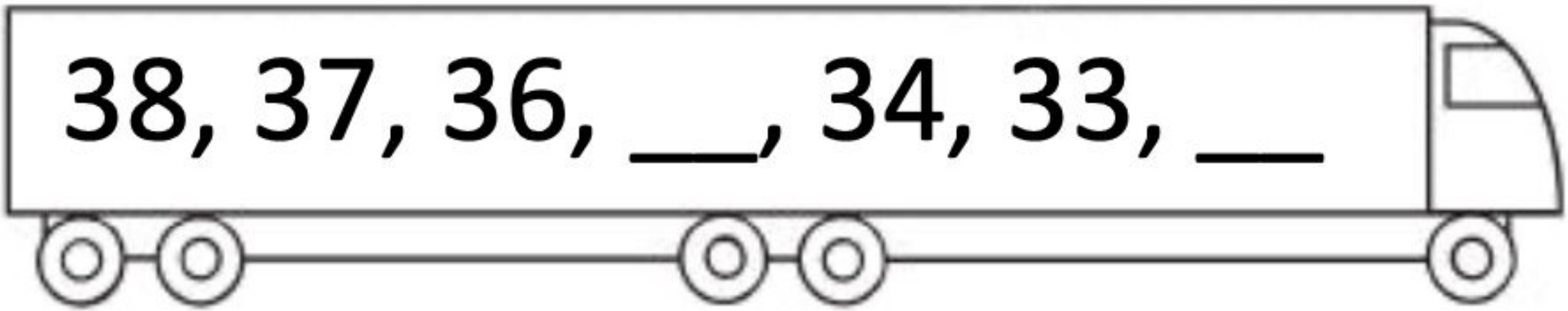

Complete the pattern by finding out if it increases or decreases and by how many each time.

Independent Task

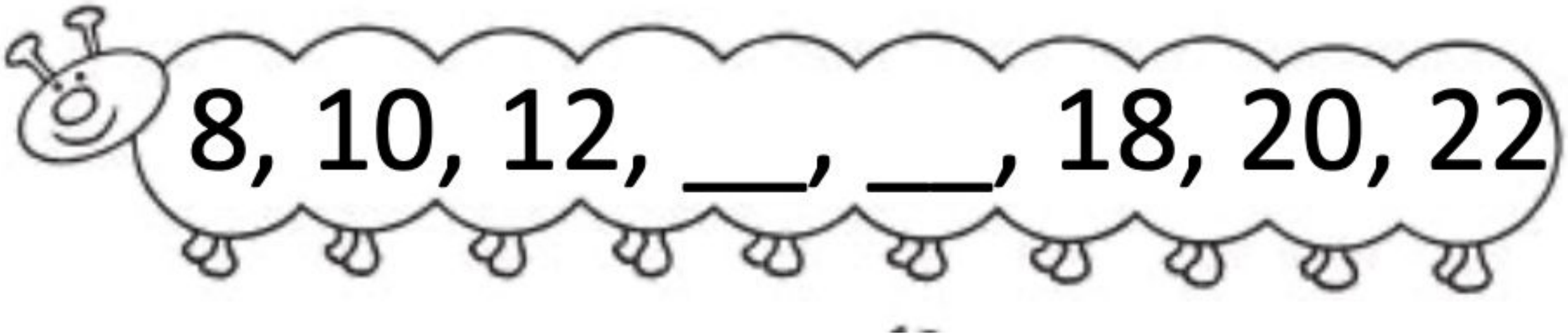

Complete the pattern by finding out if it increases or decreases and by how many each time.

Support

1	2	3	4	5	6	7	8	9	10
11	12	13	14	15	16	17	18	19	20
21	22	23	24	25	26	27	28	29	30
31	32	33	34	35	36	37	38	39	40
41	42	43	44	45	46	47	48	49	50