1) Write each number in the correct place on the number line below.

a) 370

b)

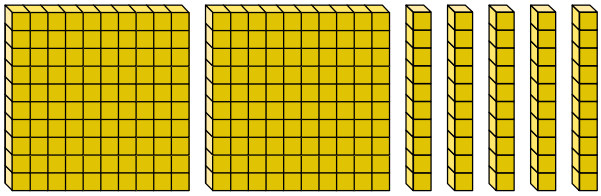

c) nine hundred and twenty-five

d)

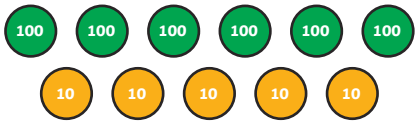

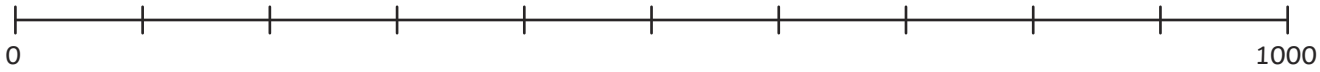

2)

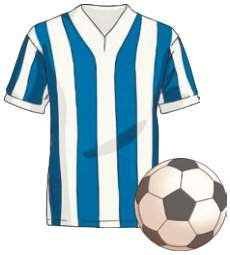

Each footballer has a number on their shirt. Their numbers are shown on this number line.

a)

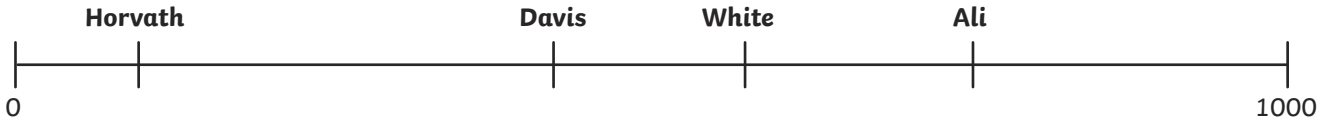

Estimate the number on each footballer's shirt:

Ali _____ Davis _____

Horvath _____ White _____

b) Look at the number line. Which footballer's number is closest to 500? _____

1) Order these representations from greatest to smallest.

greatest _____ _____ _____ _____ _____ smallest

a)

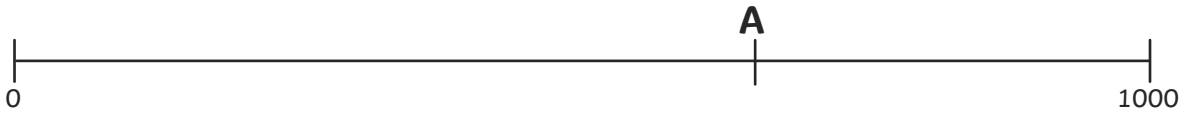

b)

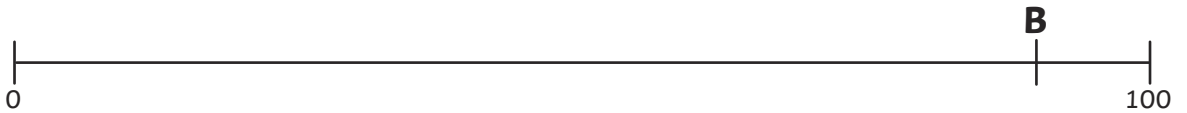

c)

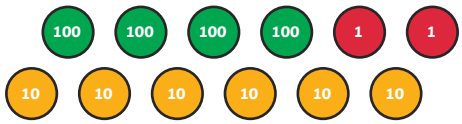

d)

three hundred and seventeen

e)

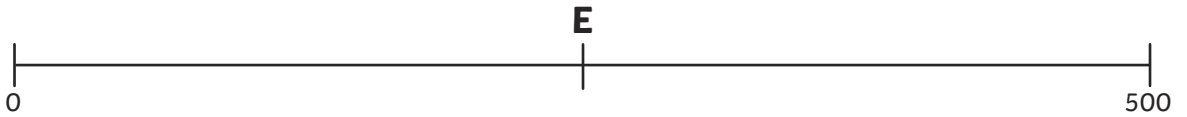

2)

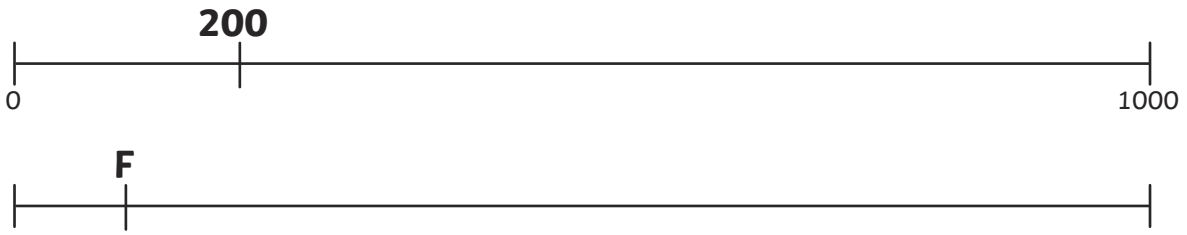

Jonah says, "I know that the arrow labelled F must be around 100."

Do you agree with him? Why/why not?

_____

_____

_____