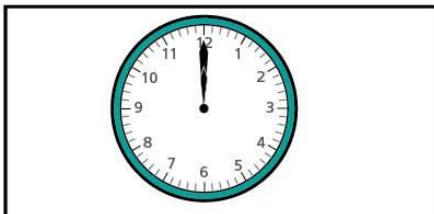
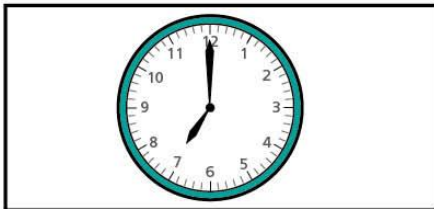
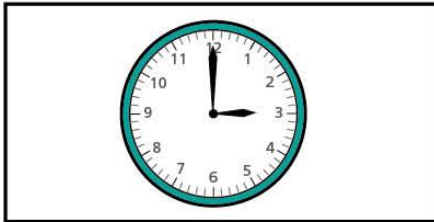


O'clock and half past

1 Match the clocks to the times.



7 o'clock

3 o'clock

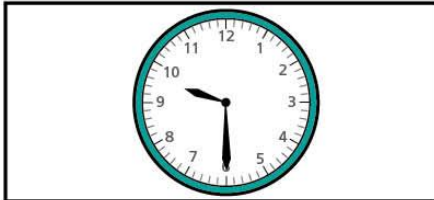
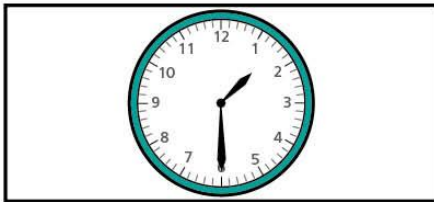
12 o'clock

10 o'clock

1 Complete the sentence.

At o'clock, the minute hand points to

2 Match the clocks to the times.



half past 4

half past 1

half past 9

half past 6

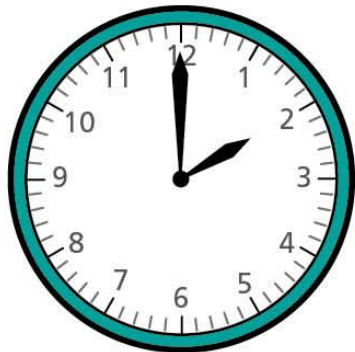
2 Complete the sentence.

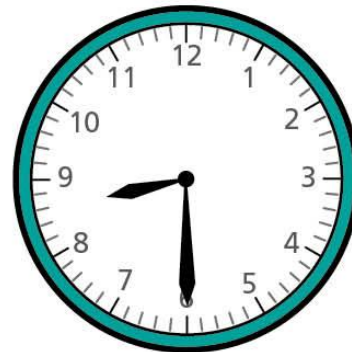
At half past, the minute hand points to

- 3 Write the time shown on each clock.
Use the word bank to help you.

o'clock

half past







3

o'clock

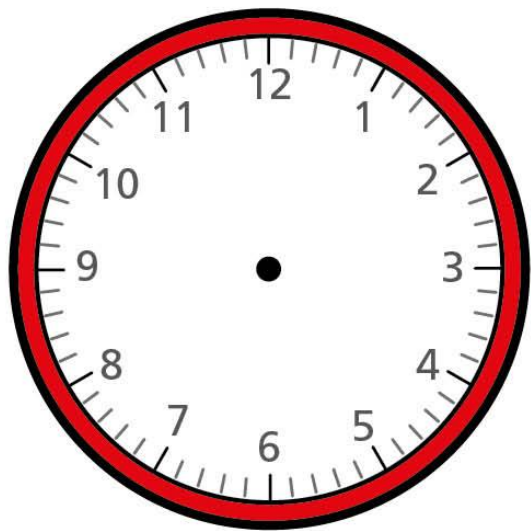
half past



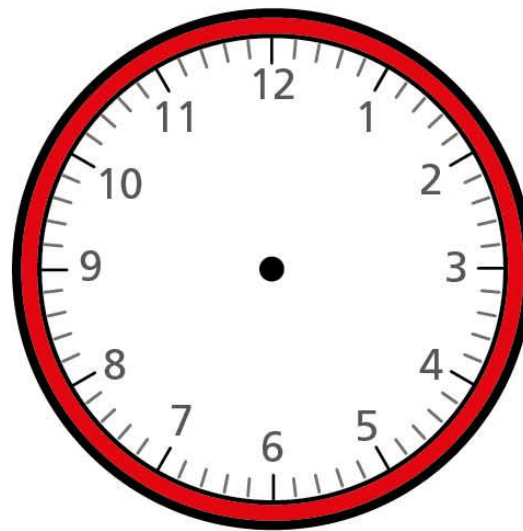




- 4 Draw hands to show the time on each clock.

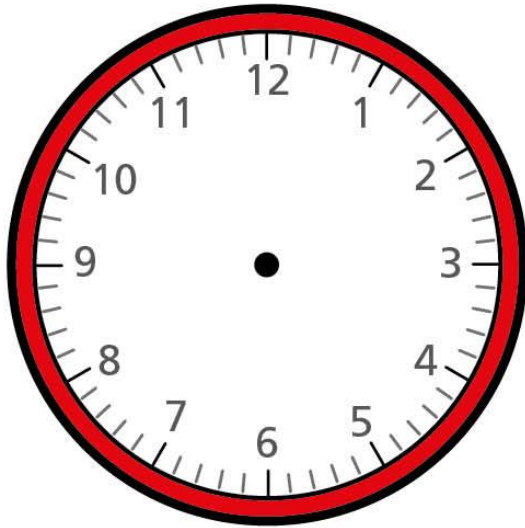


half past 11

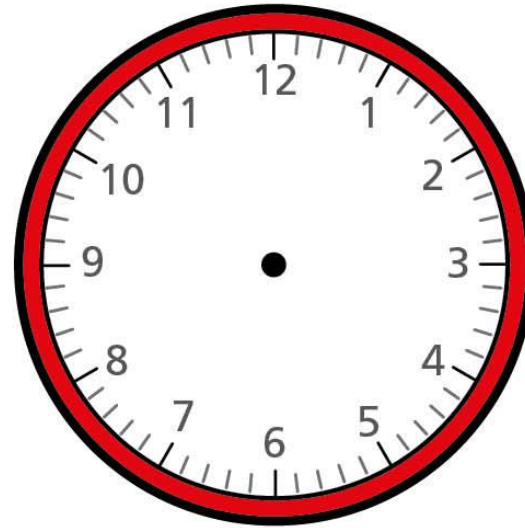


half past 3

4



4 o'clock



1 o'clock

5 Circle to show whether each sentence is true or false.

a) The clock shows 6 o'clock.

true

false

b) The clock shows half past 10

true

false

c) The clock shows half past 12

true

false

Compare answers with a partner.

