MONTHS AND YEARS

GET READY

White Rose Maths

1) How many days are there in one week?

2) How many months are there in one year?

3) How many days are there

a) in an ordinary year? b) in a leap year?

4) What month comes before January?

1) How many days are there in one week? 7

2) How many months are there in one year? 12

3) How many days are there

a) in an ordinary year? b) in a leap year?

365 366

4) What month comes before January? December

LET'S LEARN

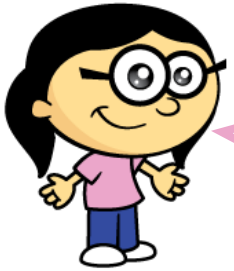

Don’t worry Tiny. I know a rhyme you can use.

30 days has September,
April, June and November,
All the rest have 31
Except February, 28 days here
Or 29 in each leap year.

I can’t remember how many days there are in each month.

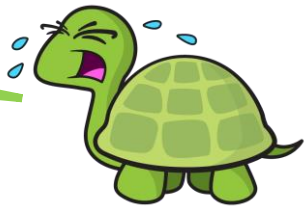

Month	Number of days
January	31
February	28 or 29
March	31
April	30
May	31
June	30
July	31
August	31
September	30
October	31
November	30
December	31

30 days has September,
April, June and November,
All the rest have 31
Except February, 28 days here
Or 29 in each leap year.

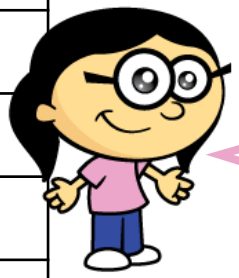

We can use the rhyme to help us complete the table.

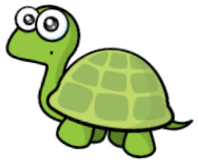

Month	Number of days
January	31
February	28 or 29
March	31
April	30
May	31
June	30
July	31
August	31
September	30
October	31
November	30
December	31

30 days has September,
April, June and November,
All the rest have 31
Except February, 28 days here
Or 29 in each leap year.

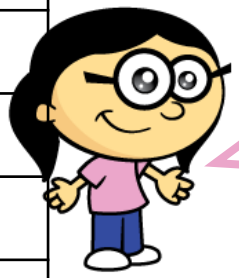

Leap years come every 4 years. 2020 was a leap year

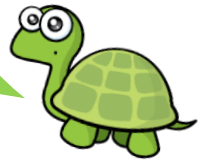

How do we know if it's a leap year?

So 2024 must be a leap year too?

YOUR TURN

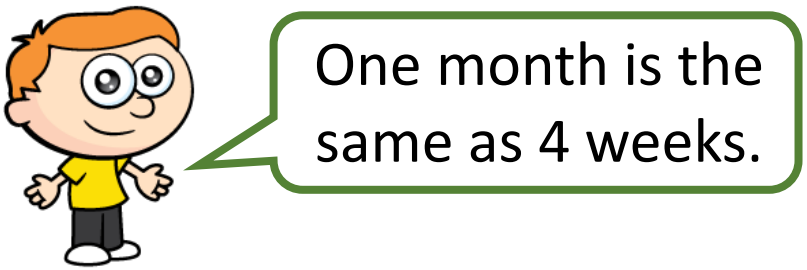

Have a go at questions 1 and 2 on the worksheet

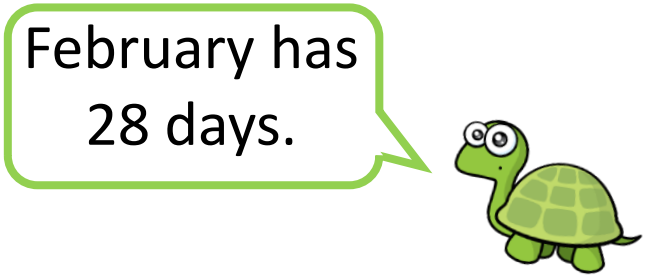

Have a think

Is Ron correct?

1 week = 7 days

4 weeks = 4 × 7 days = 28 days

One month is usually 4 weeks and 2-3 days

Here is a calendar to show December 2021

Mon	Tue	Wed	Thu	Fri	Sat	Sun
		1	2	3	4	5
6	7	8	9	10	11	12
13	14	15	16	17	18	19
20	21	22	23	24	25	26
27	28	29	30	31		

What do you know? What can you find out?

Have a think

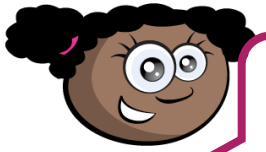

December starts on a Wednesday.

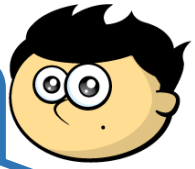

So the 30th November must be a Tuesday.

Mon	Tue	Wed	Thu	Fri	Sat	Sun
		1	2	3	4	5
6	7	8	9	10	11	12
13	14	15	16	17	18	19
20	21	22	23	24	25	26
27	28	29	30	31		

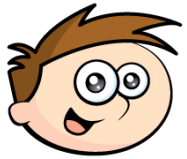

There are 5 Fridays in December.

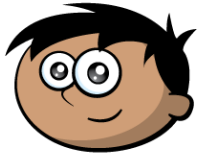

But only 4 Saturdays.

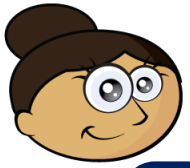

Christmas day is on a Saturday.

December has 31 days! I know that from the rhyme!

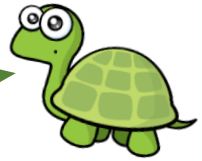

This number line represents one year.

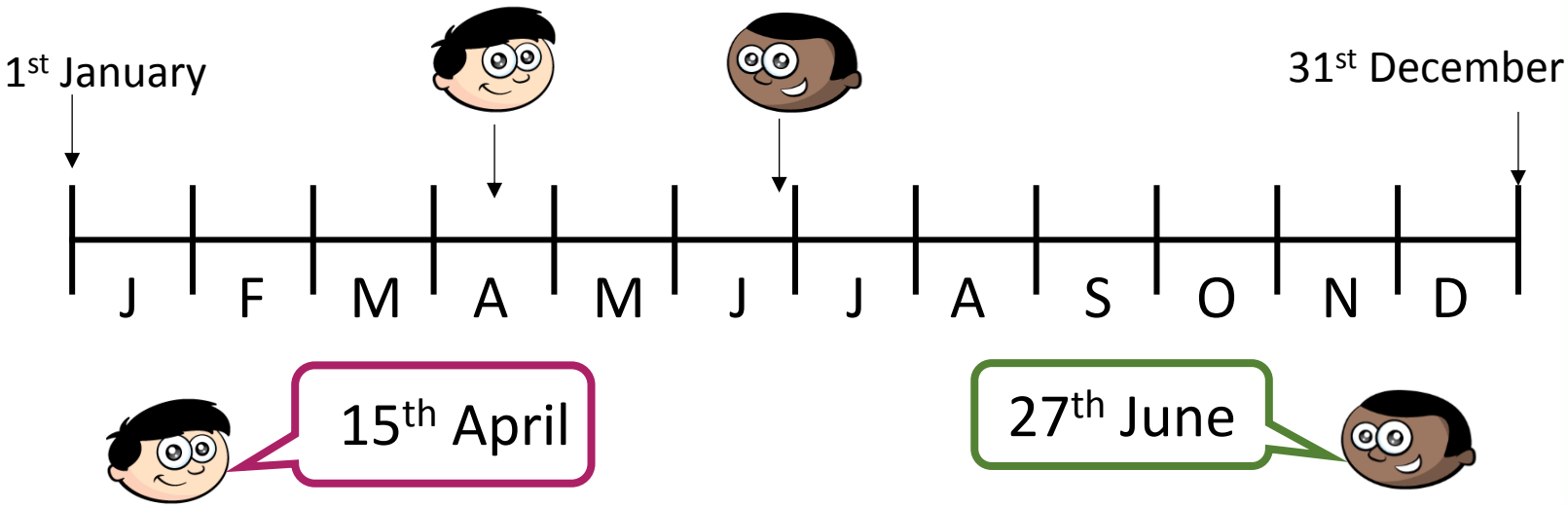

Dexter and Mo draw arrows to mark their birthdays

Estimate the date of their birthdays.

Have a think

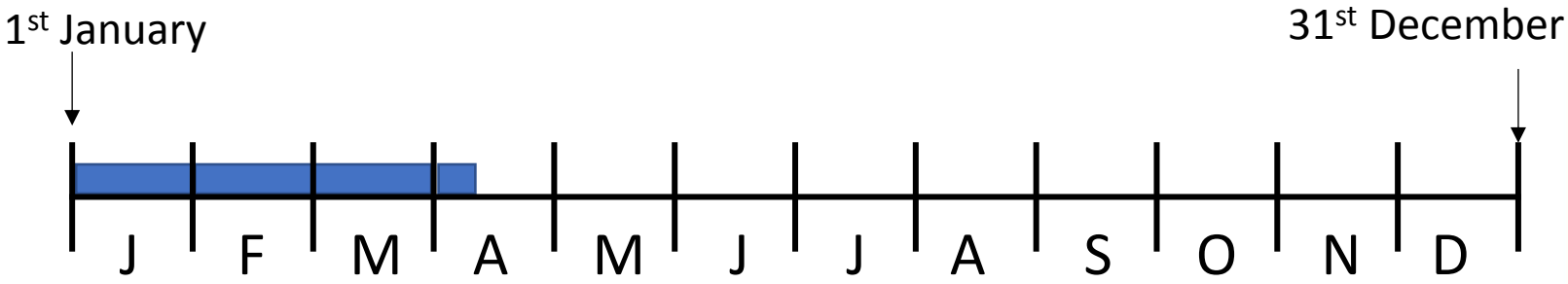

This number line represents one year.

31 28 31 10

$31 + 28 + 31 = 90$ days

$30 + 20 + 30 = 80$

$8 + 1 + 1 = 10$

What date will the hundredth day of the year be if this is not a leap year?

Have a think

The hundredth day would be on the 10th April.

YOUR TURN

Have a go at the rest of the questions on the worksheet