10 More 10 Less

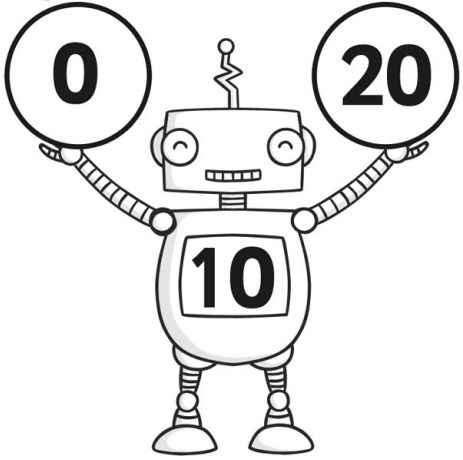

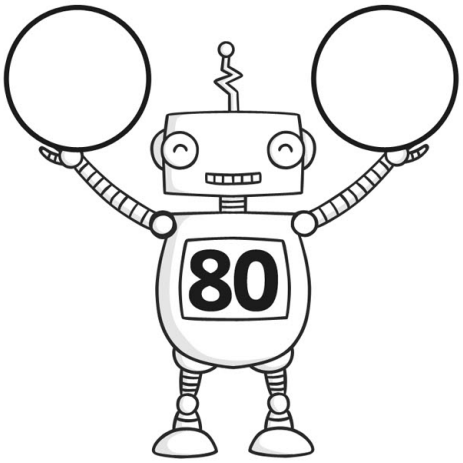

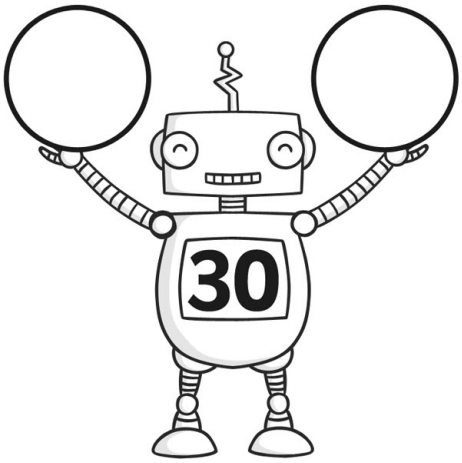

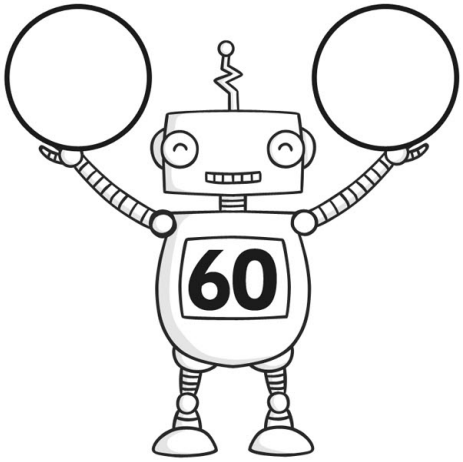

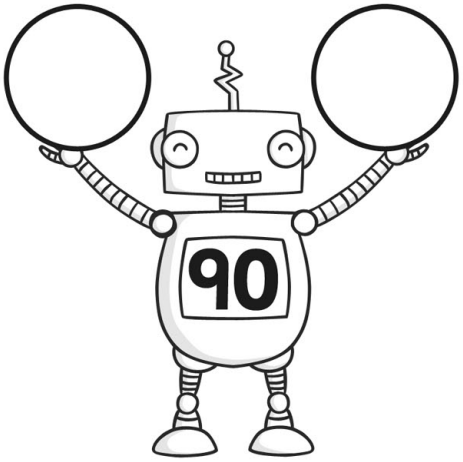

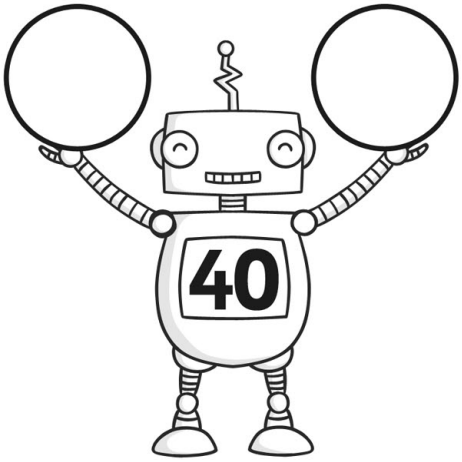

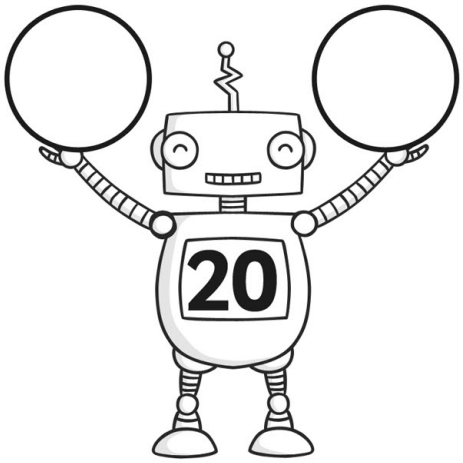

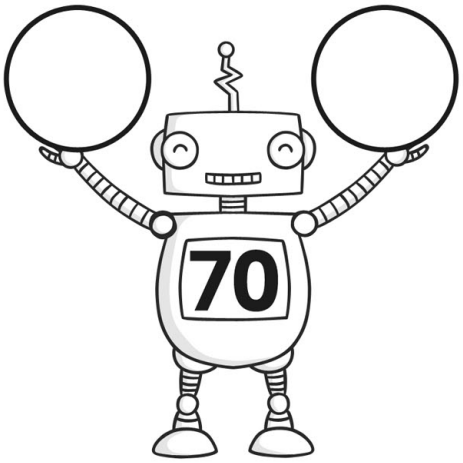

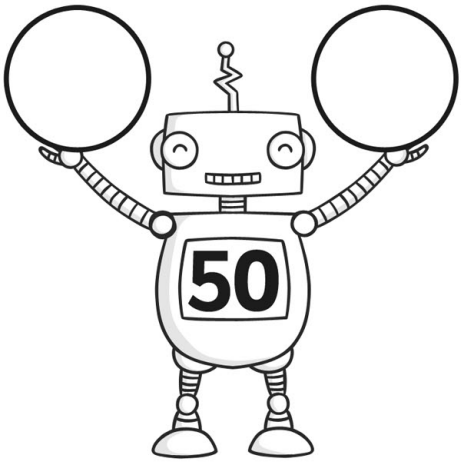

Can you find 10 more than and 10 less than the number in the robot's tummy?

E.g.

10 More 10 Less

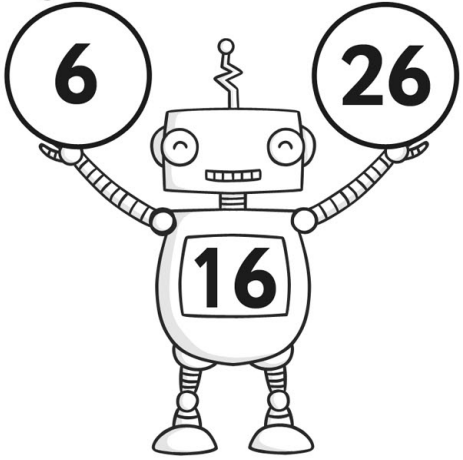

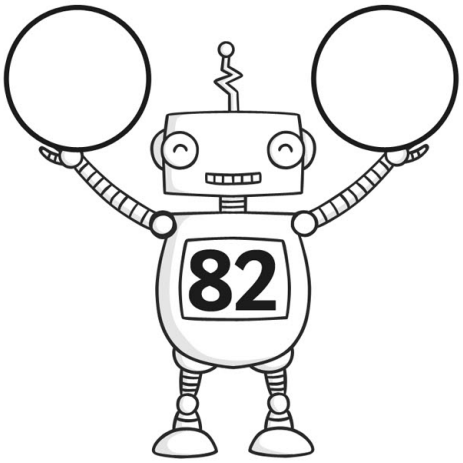

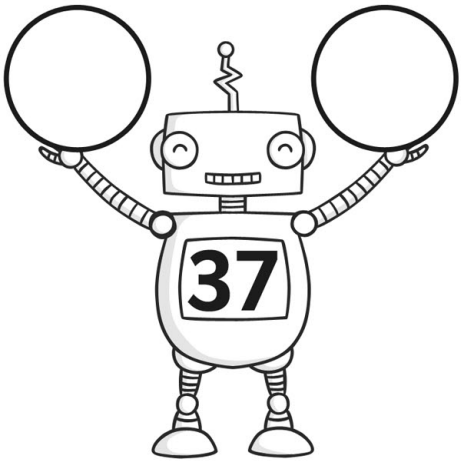

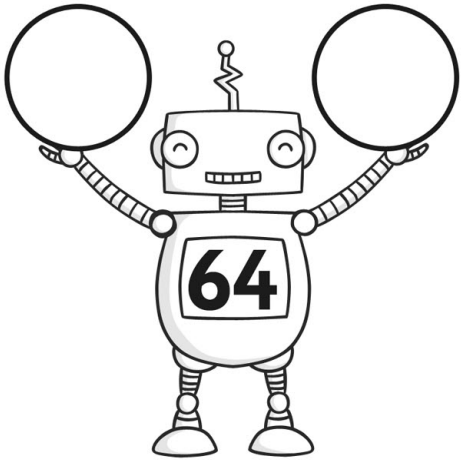

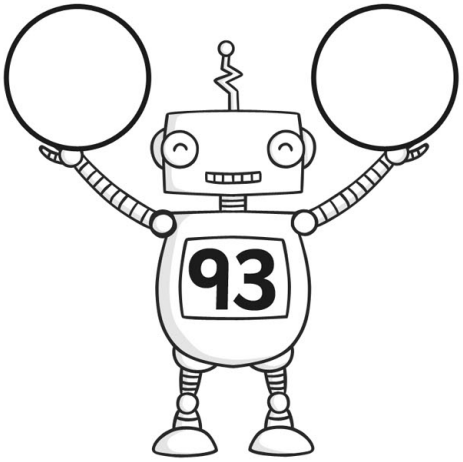

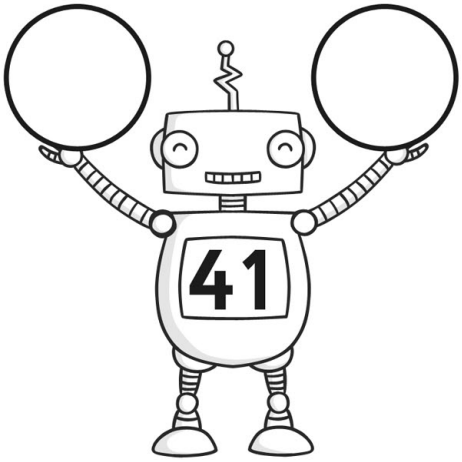

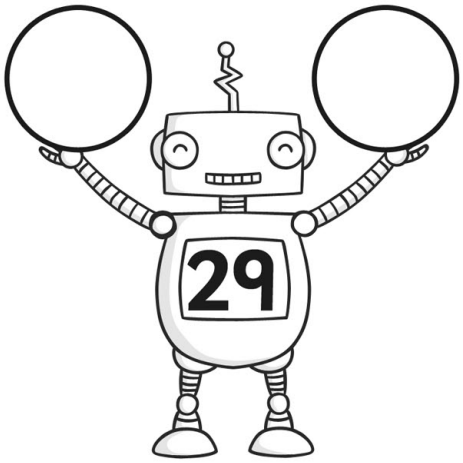

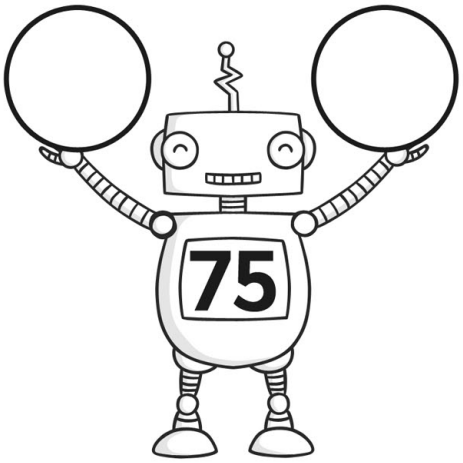

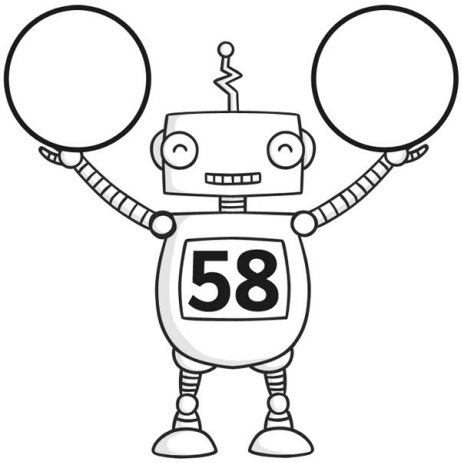

Can you find 10 more than and 10 less than the number in the robot's tummy?

E.g.

10 More 10 Less

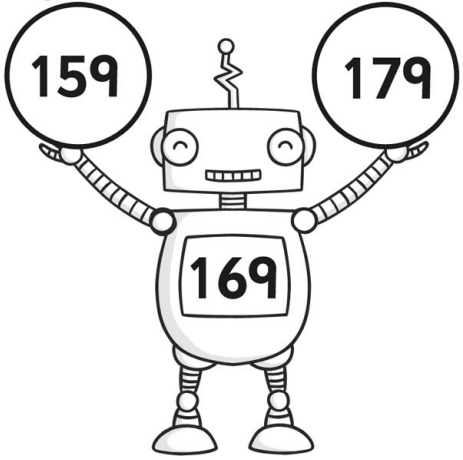

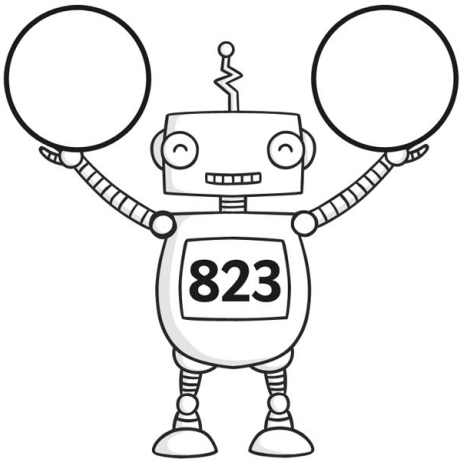

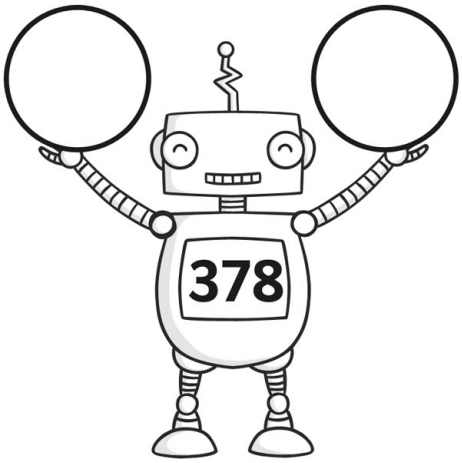

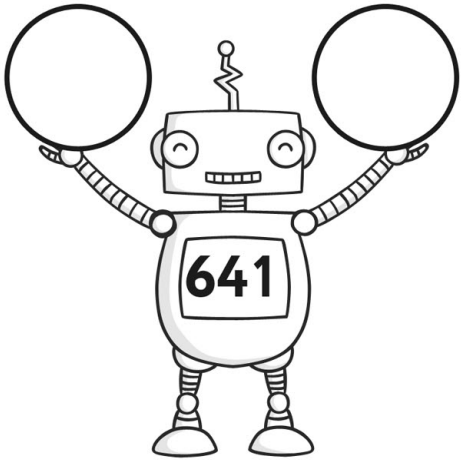

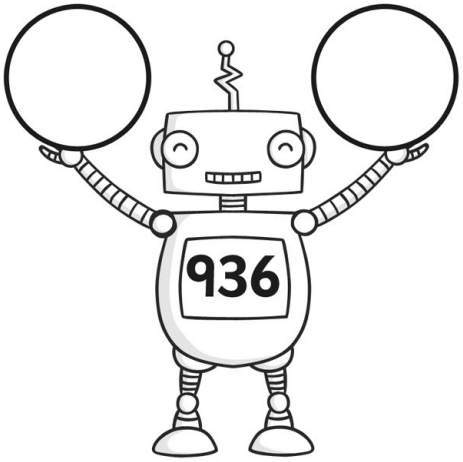

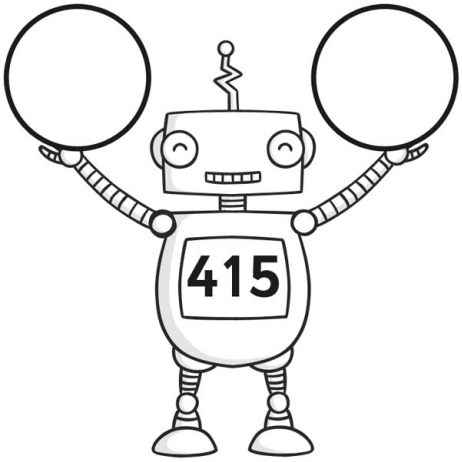

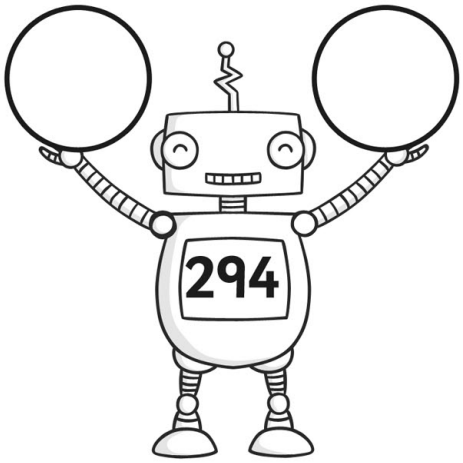

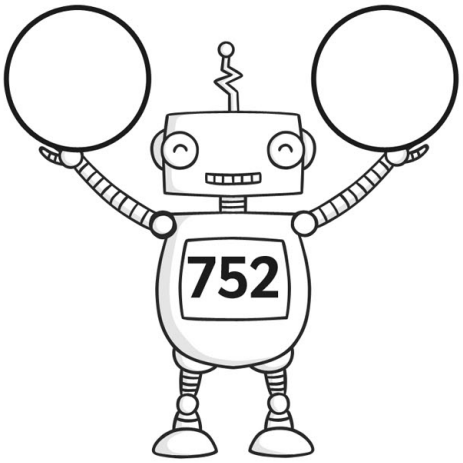

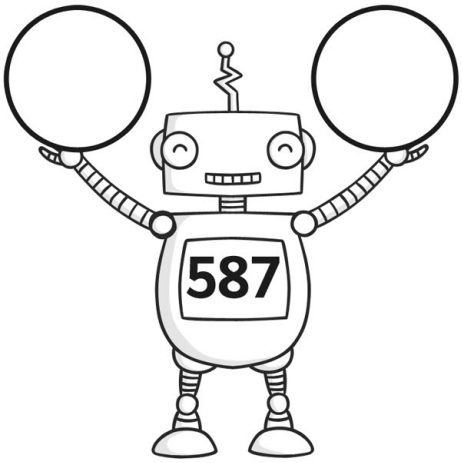

Can you find 10 more than and 10 less than the number in the robot's tummy?

E.g.

10 More 10 Less Answers

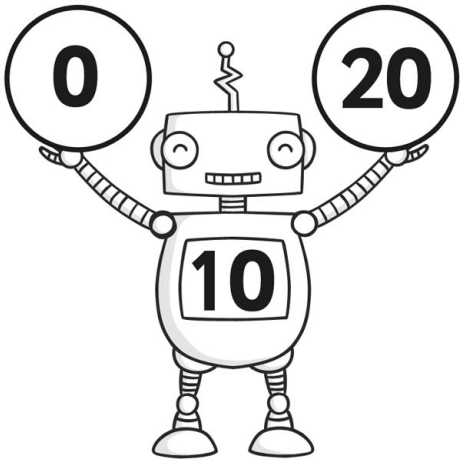

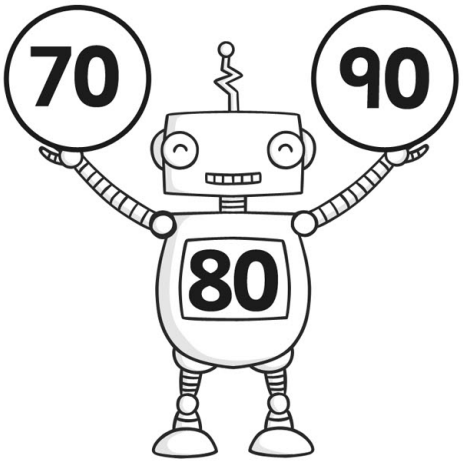

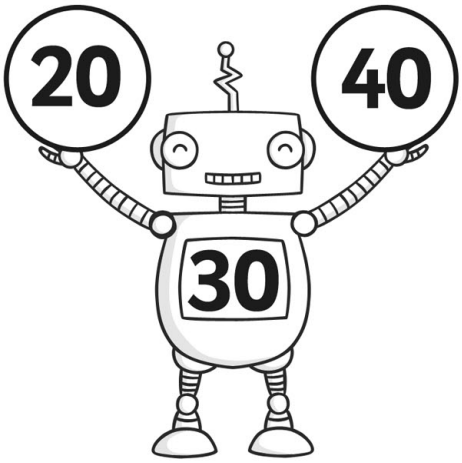

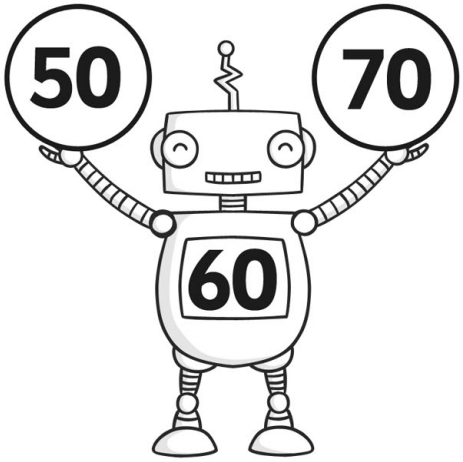

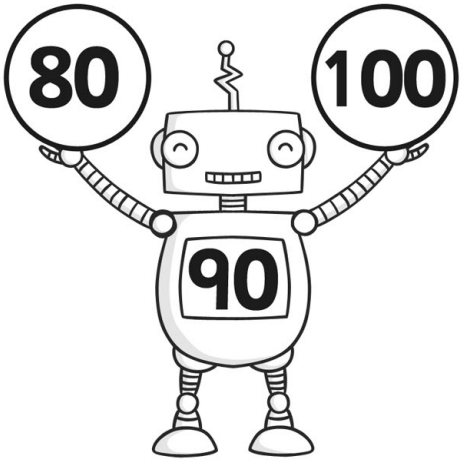

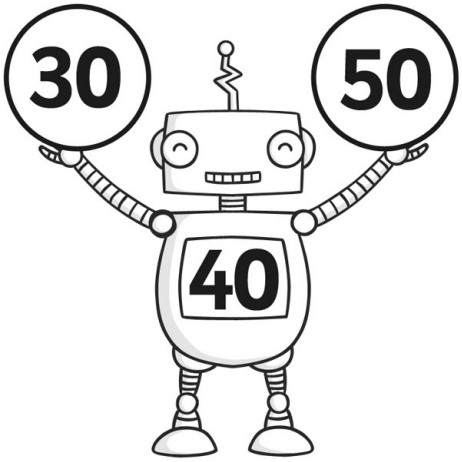

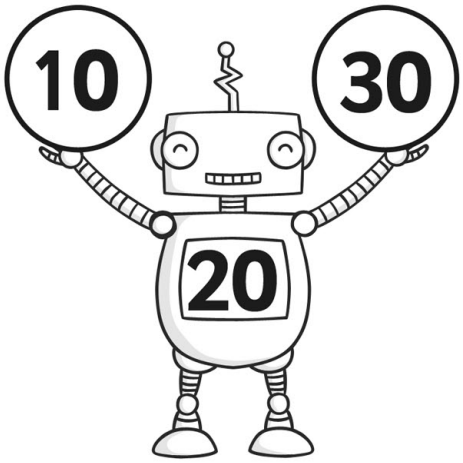

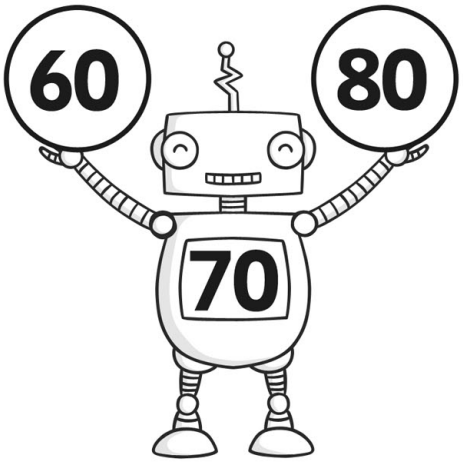

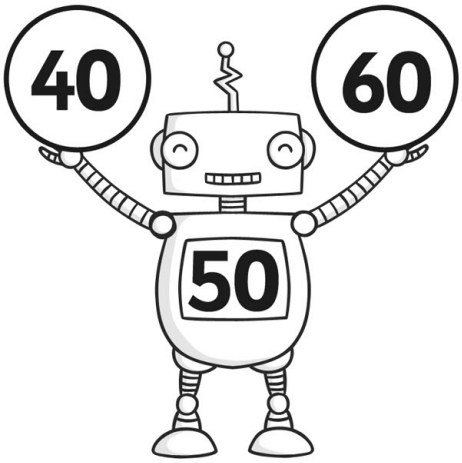

10 More 10 Less Answers

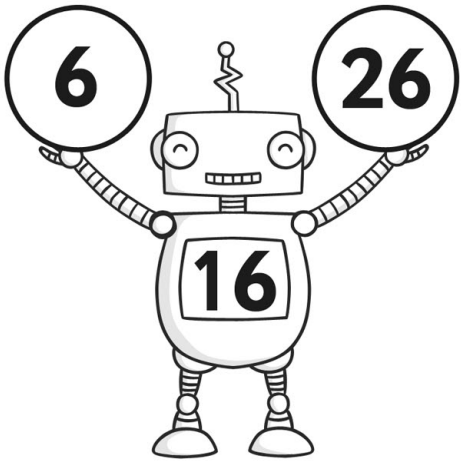

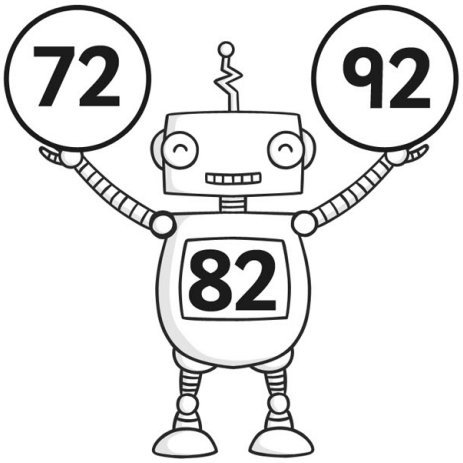

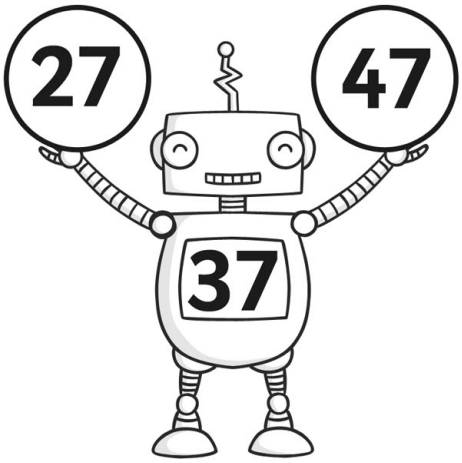

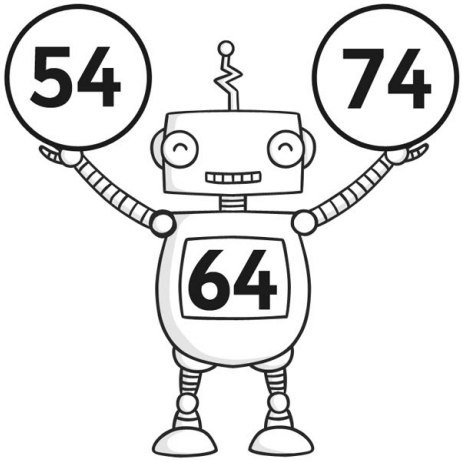

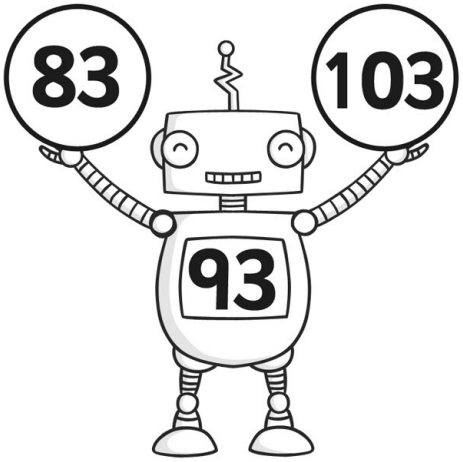

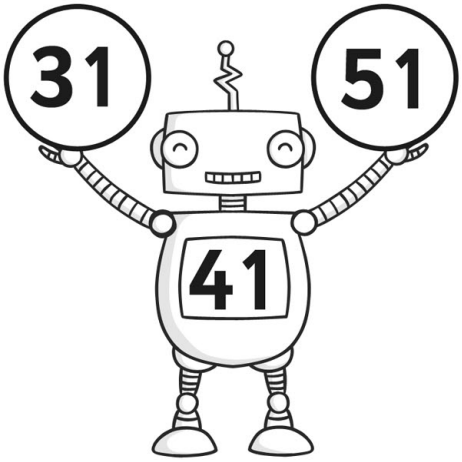

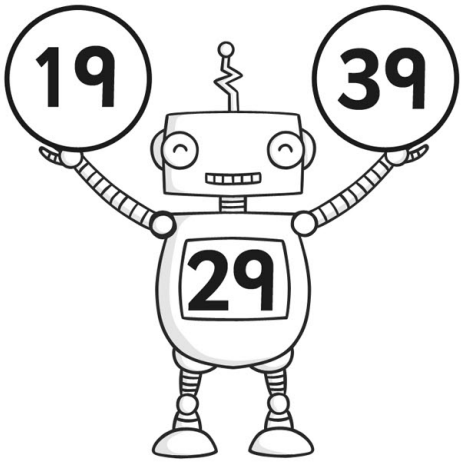

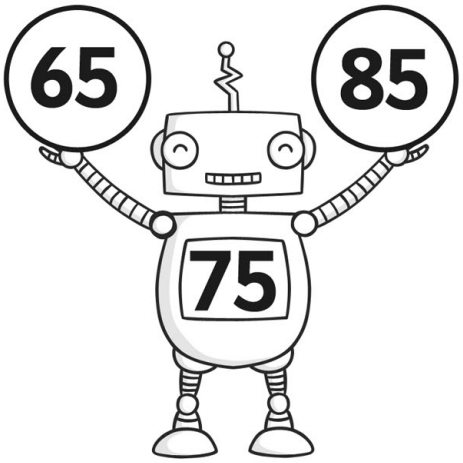

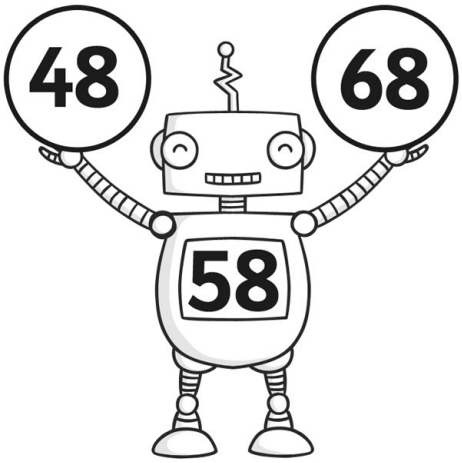

10 More 10 Less Answers

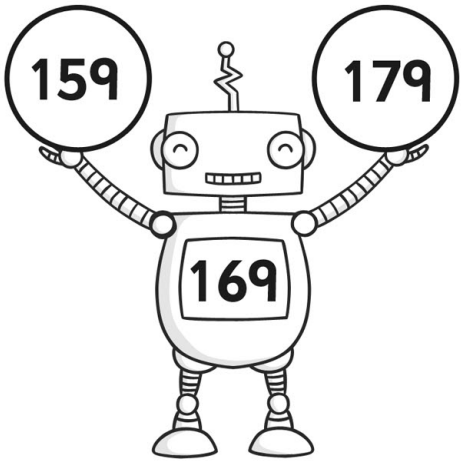

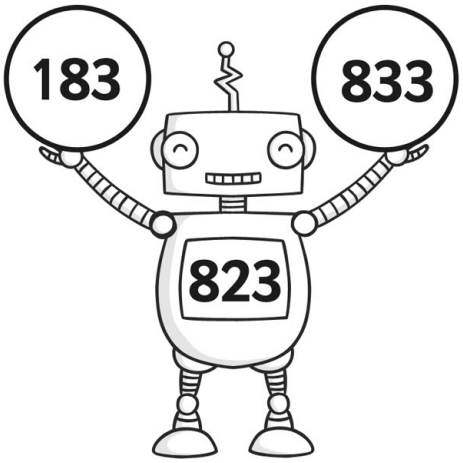

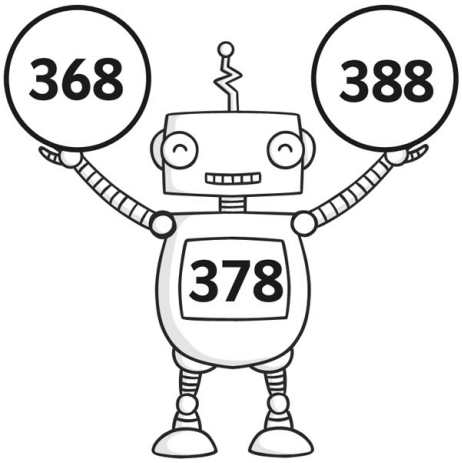

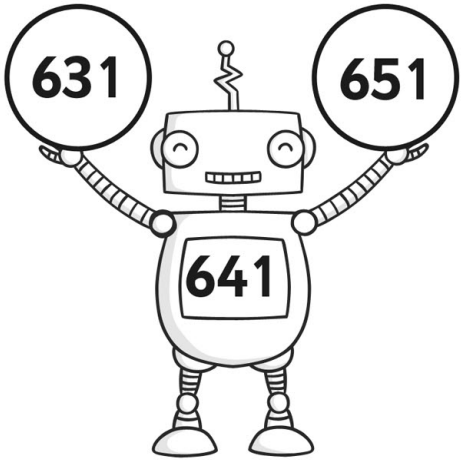

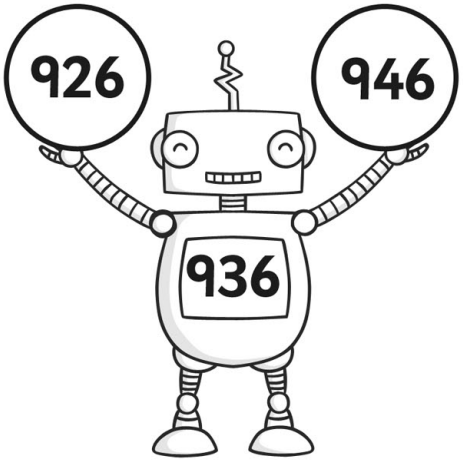

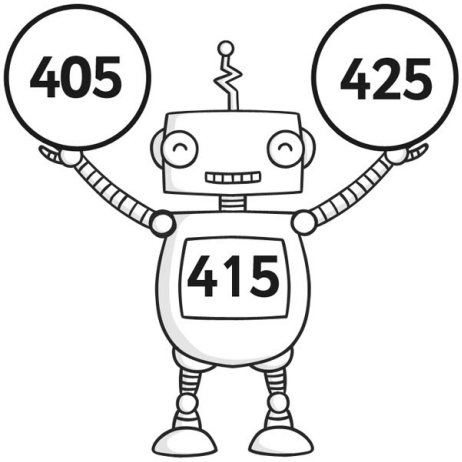

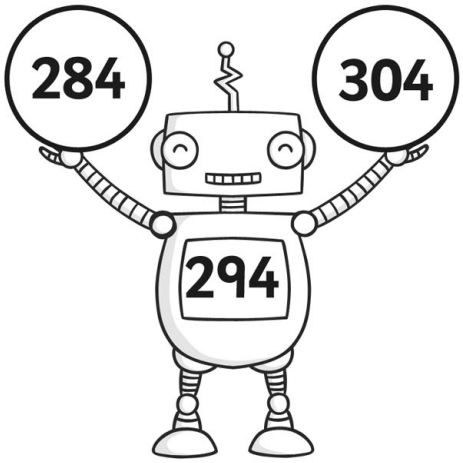

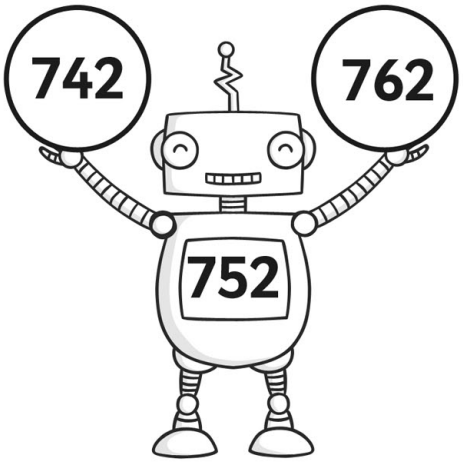

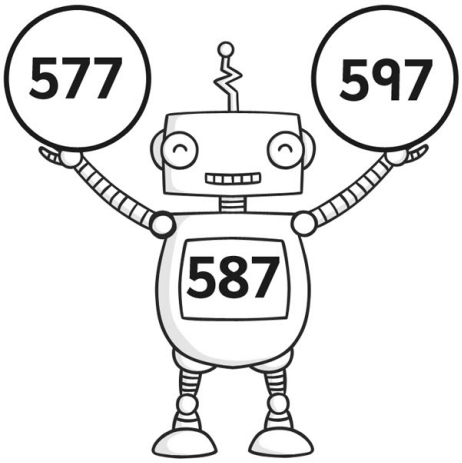